Name _____ Date _____

How Many Does It Take?

Snake

Fill in the snake three different ways. Outline the pattern blocks you use.

First Way

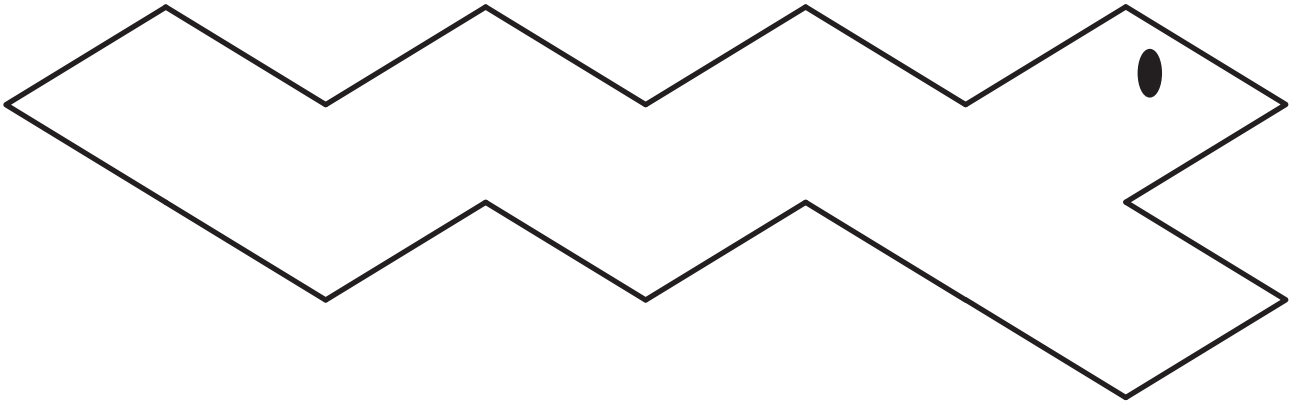

Second Way

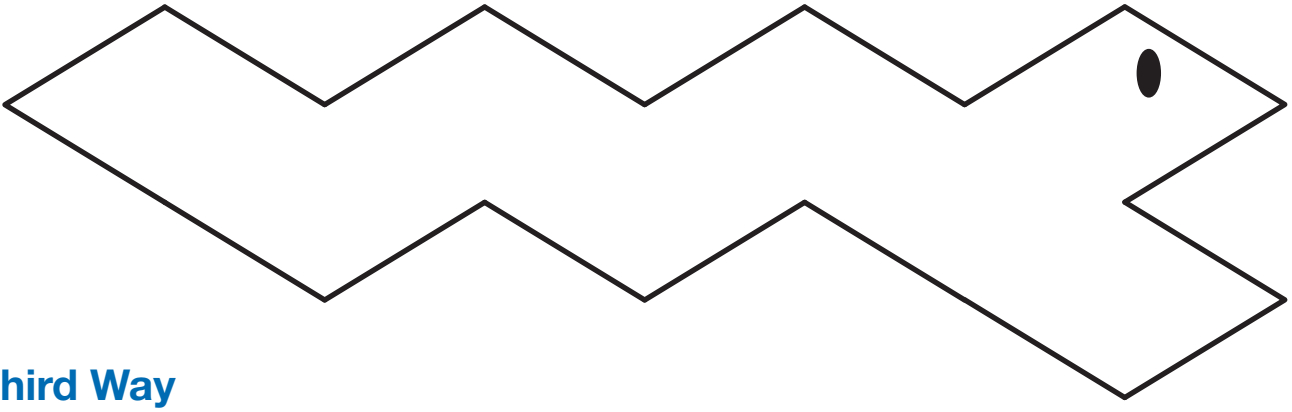

Third Way

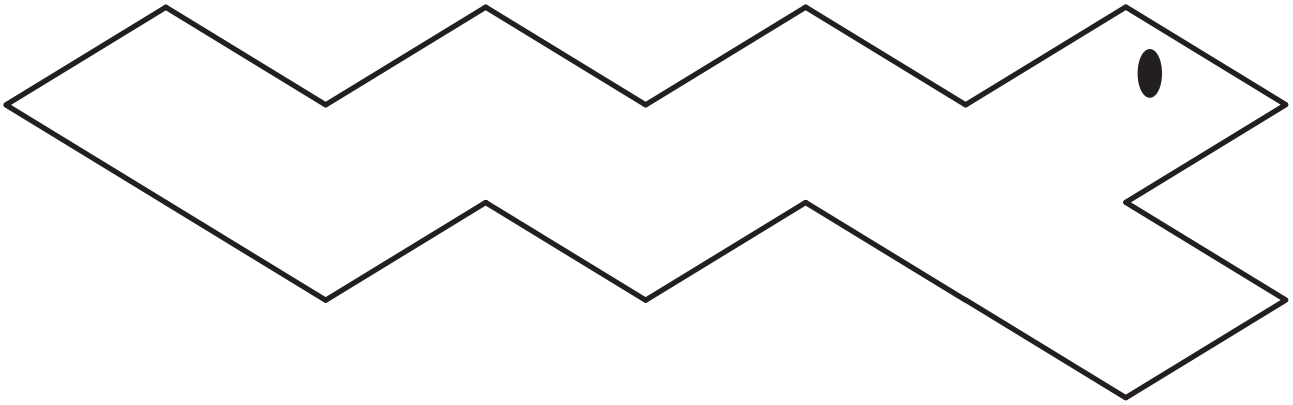

Copyright © Kendall Hunt Publishing Company

Name _____ Date _____

Rocket

Fill in the rocket two different ways. Outline the pattern blocks you use.

First Way

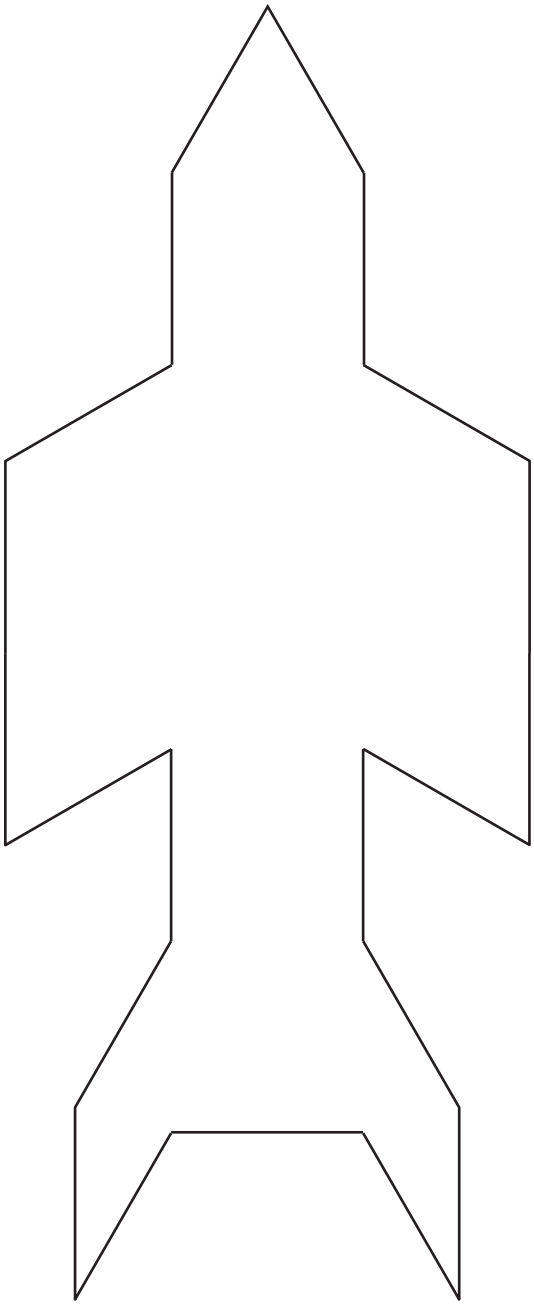

Second Way

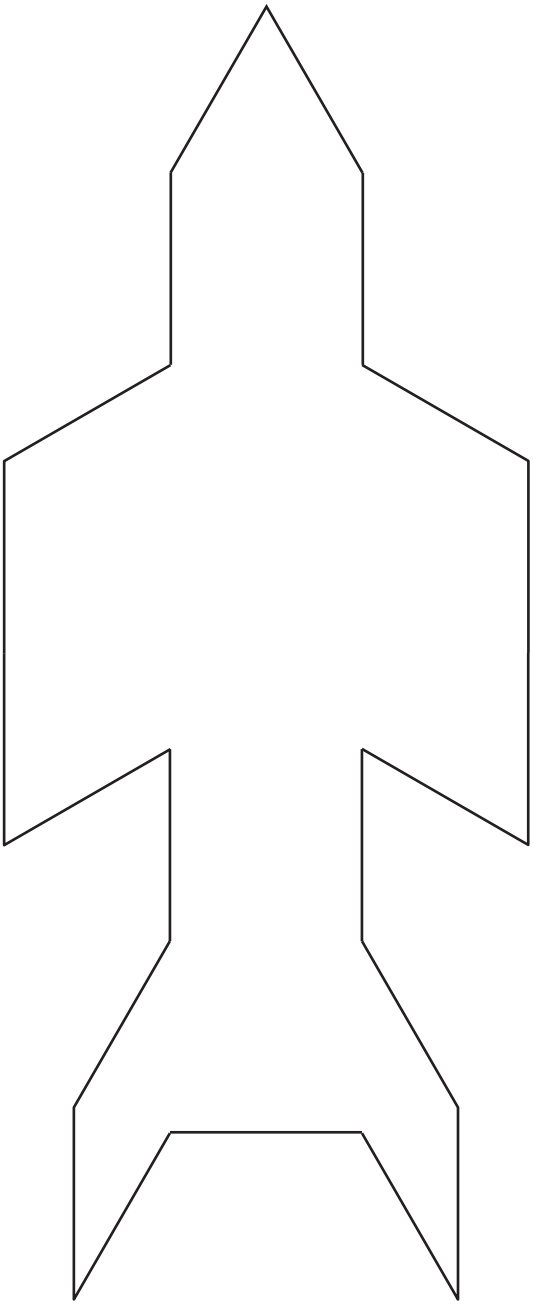

Copyright © Kendall Hunt Publishing Company

Name _____ Date _____

Snake Table

Write how many of each block you used for each way.
Then write the total number of blocks for each way.

Blocks for the Snake

Block	First Way	Second Way	Third Way
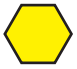			
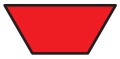			
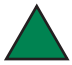			
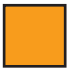			
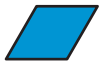			
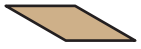			
Total			

Copyright © Kendall Hunt Publishing Company

Name _____ Date _____

Rocket Table

Write how many of each block you used for each way.
Then write the total number of blocks for each way.

Blocks for the Rocket

Shape	First Way	Second Way
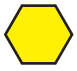		
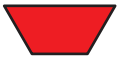		
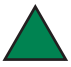		
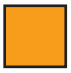		
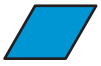		
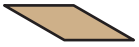		
Total		

Copyright © Kendall Hunt Publishing Company