Name _____ Date _____

Rocket Table

Write how many of each block you used for each way.
Then write the total number of blocks for each way.

Blocks for the Rocket

Shape	First Way	Second Way
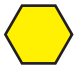		
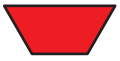		
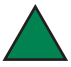		
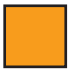		
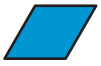		
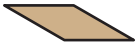		
Total		

Copyright © Kendall Hunt Publishing Company