Name _____ Date _____

# Building Shapes

**1.**

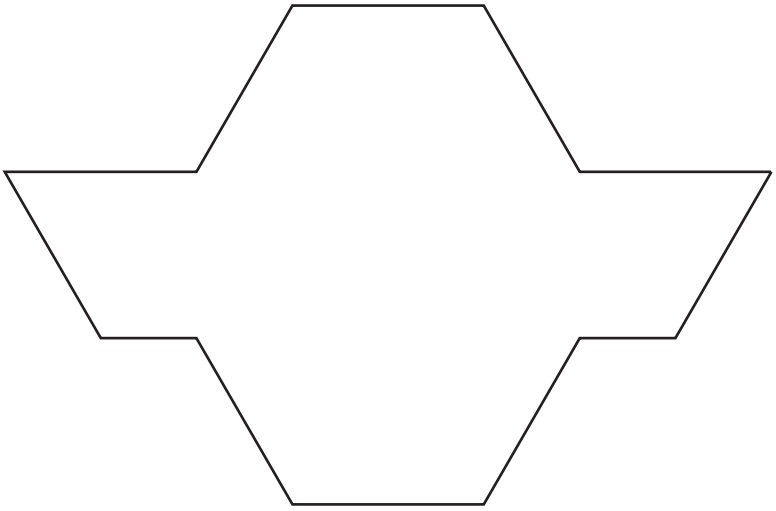

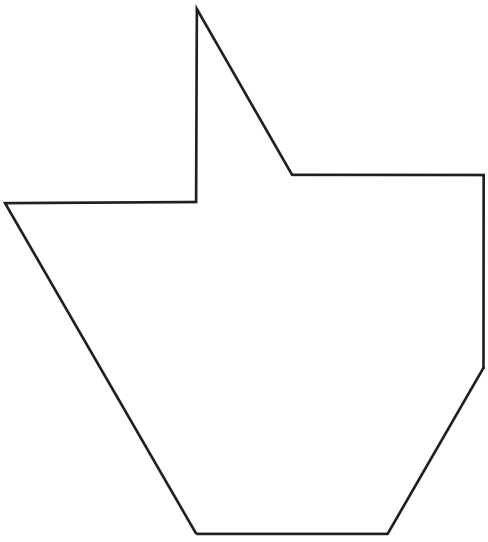

Fill each shape below with pattern blocks. Circle the shape that can be made with a square.

How did you know where to put the square? _____

_____

_____

Copyright © Kendall Hunt Publishing Company

Name _____ Date _____

**2.**

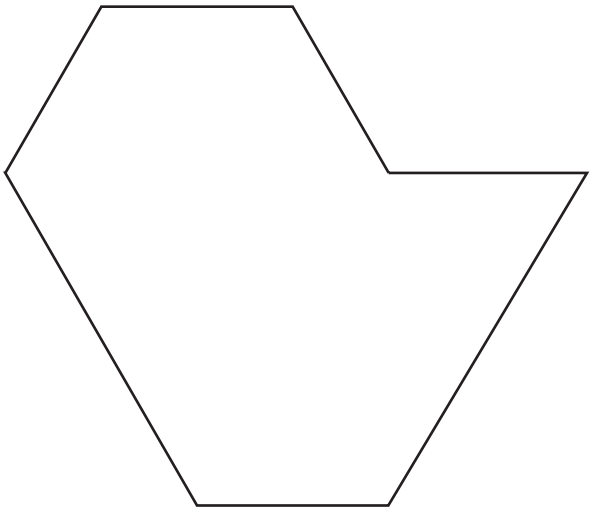

Make this shape in two different ways. Trace your answers.

First way

Second way

Copyright © Kendall Hunt Publishing Company

Name _____ Date _____

**3.**

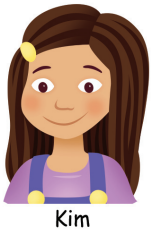

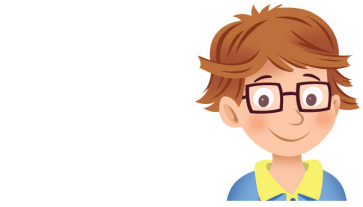

Kim, Ana, and Sam filled in the same shape with pattern blocks. Kim said, "You did it the same way I did."

Who is Kim talking to? Tell how you know.

_____

_____

_____

Copyright © Kendall Hunt Publishing Company

Name _____ Date _____



| Building Shapes Feedback Box | Expectation | Check In | Comments |
|---|---|---|---|
| Describe the properties of two-dimensional shapes. [Q# 1 and 3] | E2 | | |
| Compose and decompose two-dimensional shapes using pattern blocks. [Q# 2] | E4 | | |
| Justify visual and spatial reasoning by identifing geometric properties. [Q# 1 and 3] | E5 | | |



Copyright © Kendall Hunt Publishing Company