Name _____ Date _____

Cubes and Ten Frames

Show the number of cubes in the ten frame. Write the number.

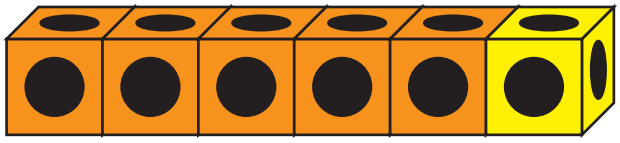

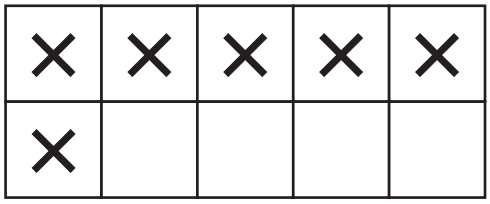

Example

6

1.

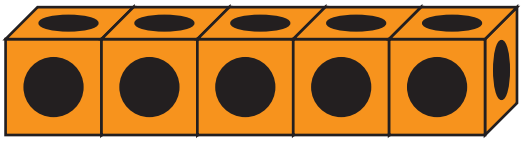

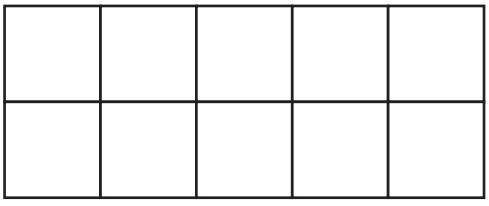

_____

2.

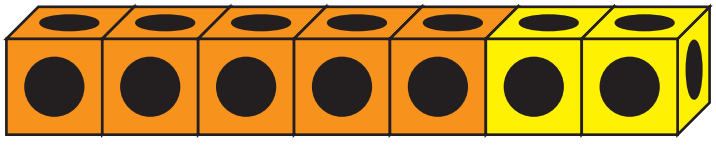

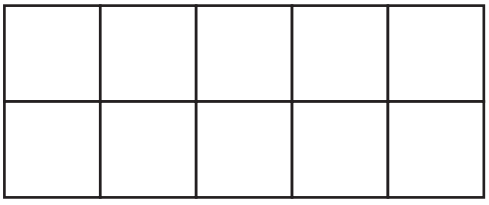

_____

Copyright © Kendall Hunt Publishing Company