Name _____ Date _____

Shirt and Pants Pockets

Record the number of shirt pockets, pants pockets, and total pockets. Then write a number sentence.

1.

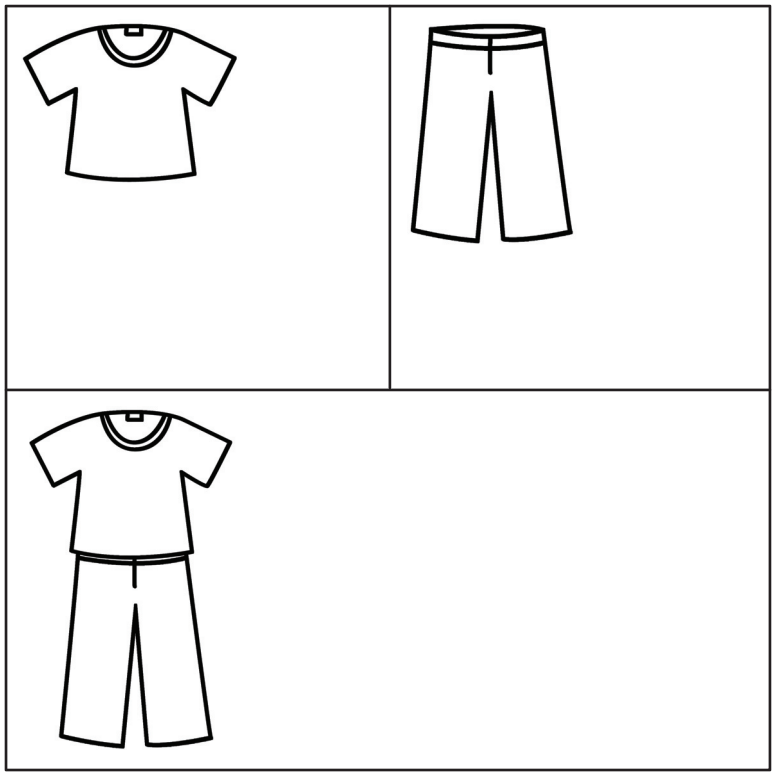

☐ + ☐ = ☐

2.

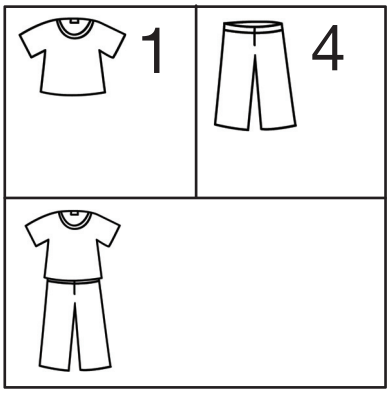

☐ + ☐ = ☐

3.

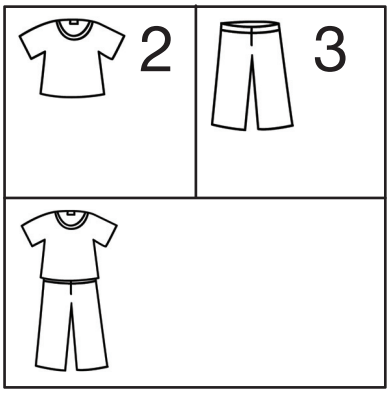

☐ + ☐ = ☐

Copyright © Kendall Hunt Publishing Company

Name _____ Date _____

4.

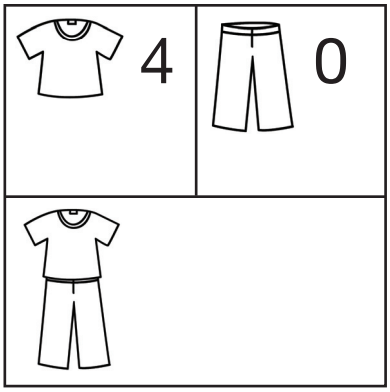

☐ + ☐ = ☐

5.

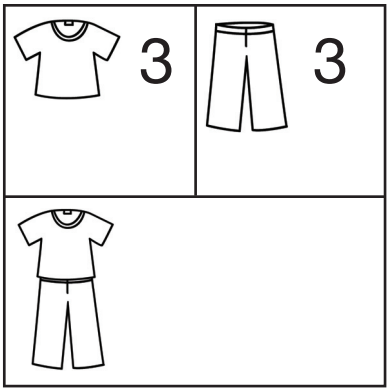

☐ + ☐ = ☐

6.

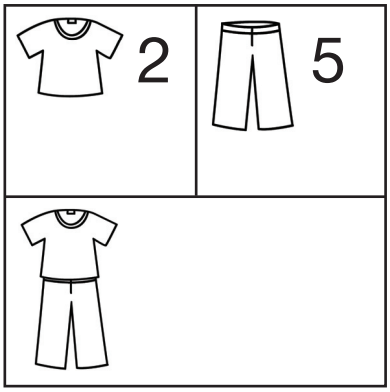

☐ + ☐ = ☐

7.

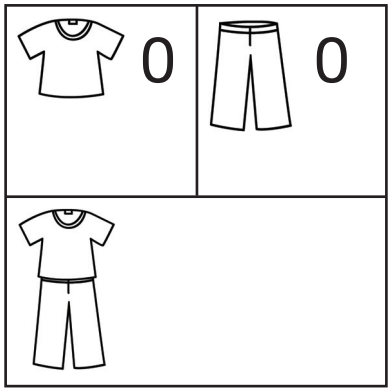

☐ + ☐ = ☐

8.

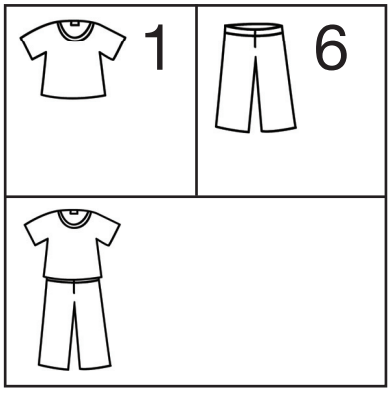

☐ + ☐ = ☐

9.

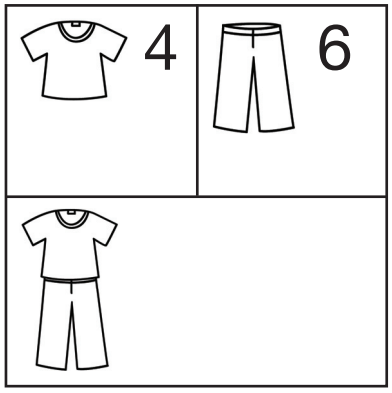

☐ + ☐ = ☐

Copyright © Kendall Hunt Publishing Company