


Shirt and Pants Pockets


Record the number of shirt pockets, pants pockets, and total pockets. Then write a number sentence.

1.




$$\square + \square = \square$$

2.



$$\square + \square = \square$$

3.



$$\square + \square = \square$$