Name _____ Date _____

4.

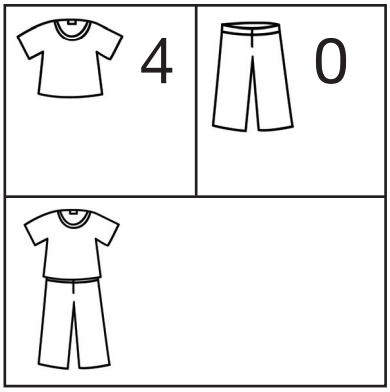

☐ + ☐ = ☐

5.

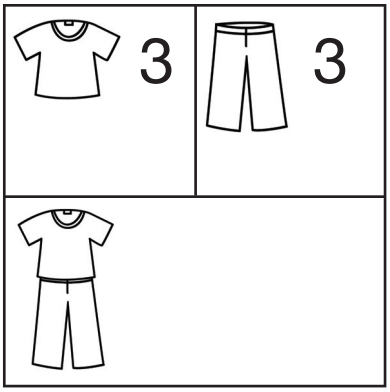

☐ + ☐ = ☐

6.

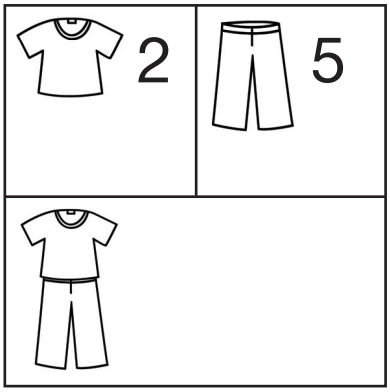

☐ + ☐ = ☐

7.

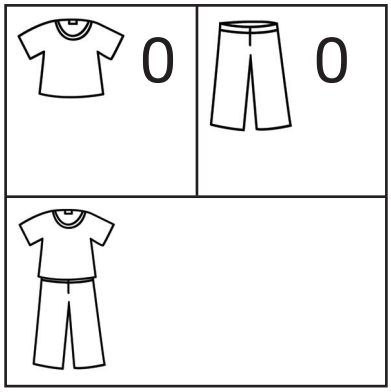

☐ + ☐ = ☐

8.

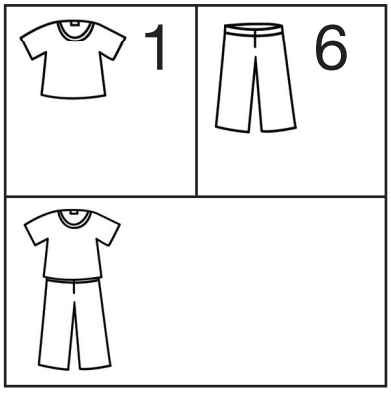

☐ + ☐ = ☐

9.

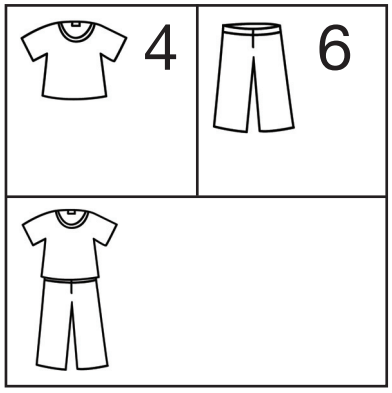

☐ + ☐ = ☐

Copyright © Kendall Hunt Publishing Company