Name _____ Date _____

Pocket Parts

Find the total number of pockets for each outfit. Then write a number sentence on the line.

1.

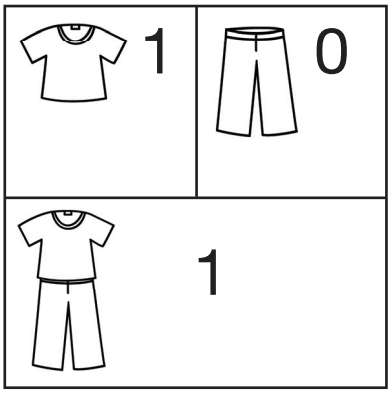

$1 + 0 = 1$

2.

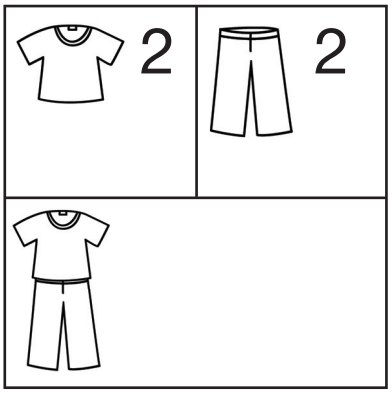

_____

3.

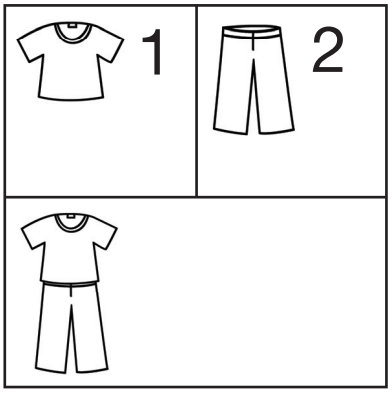

_____

4.

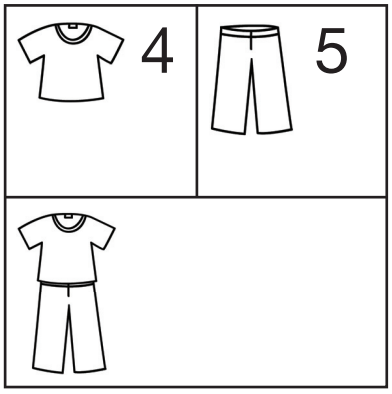

_____

5.

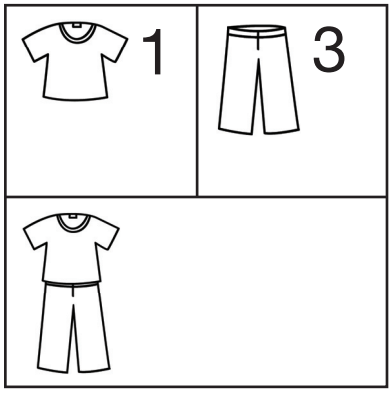

_____

6.

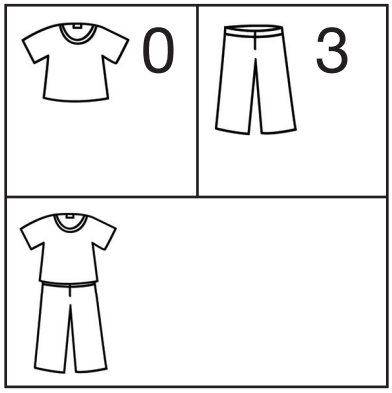

_____

Copyright © Kendall Hunt Publishing Company