Name _____ Date _____

How Many Pockets?

Find the total number of pockets for each outfit. Then write a number sentence on the line.

1.

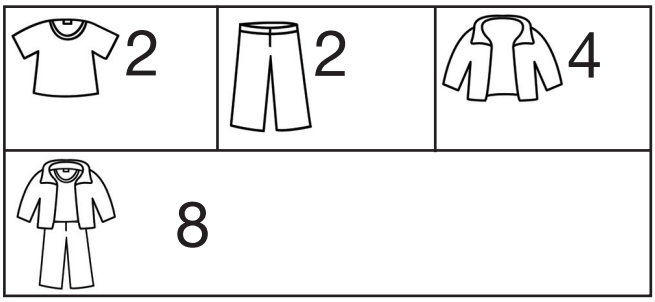

2 + 2 + 4 = 8

2.

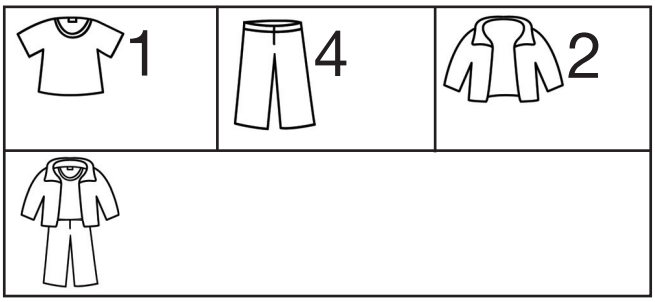

_____

3.

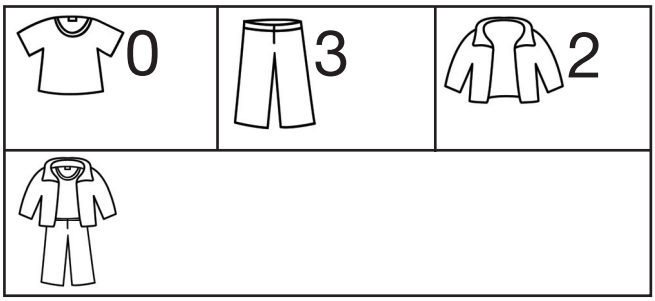

_____

4.

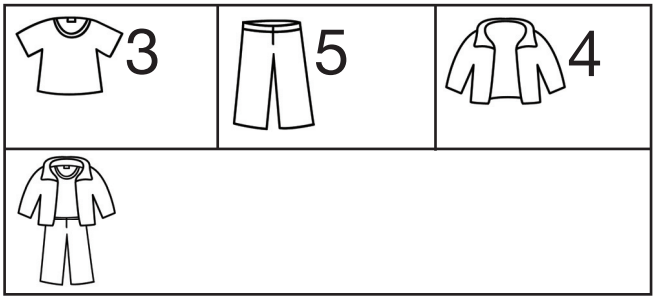

_____

Copyright © Kendall Hunt Publishing Company

Name _____ Date _____

5.

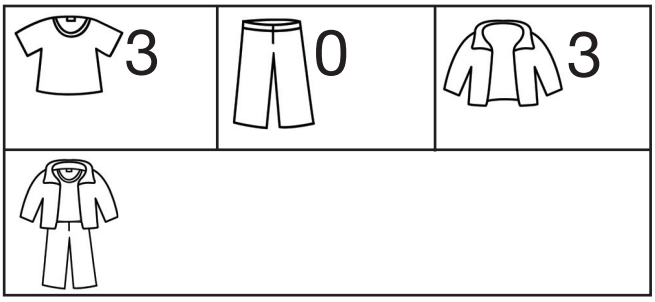

_____

6.

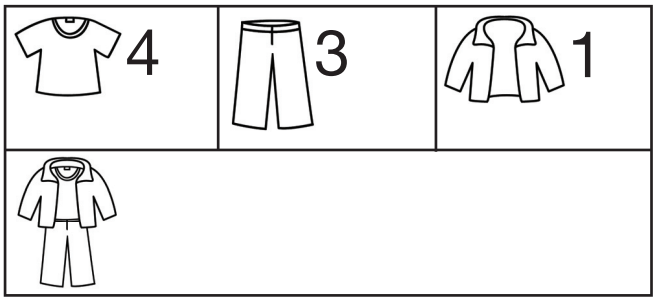

_____

7.

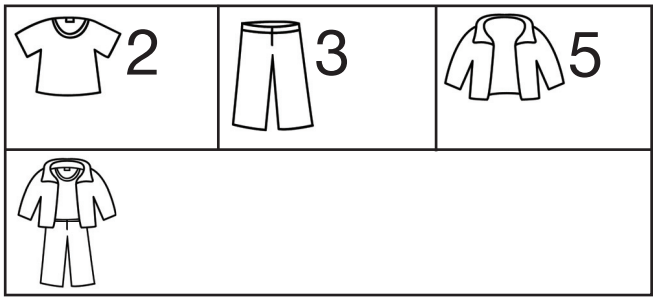

_____

8.

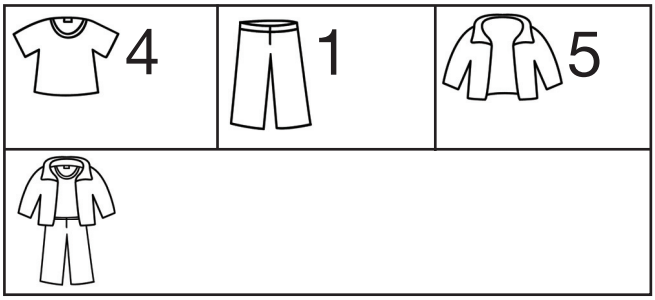

_____

Copyright © Kendall Hunt Publishing Company