Name _____ Date _____

# How Many Pockets?

**Find the total number of pockets for each outfit. Then write a number sentence on the line.**

**1.**

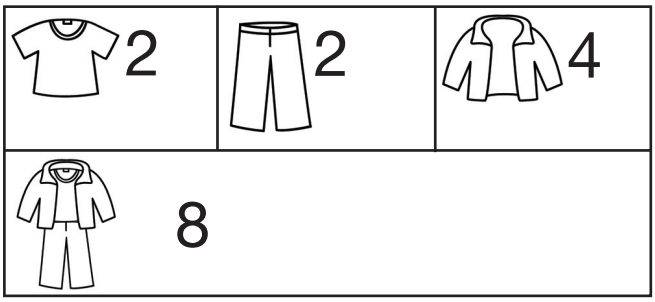


2 + 2 + 4 = 8

**2.**

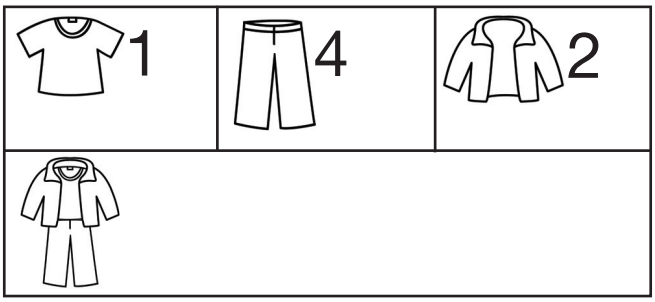


_____

**3.**

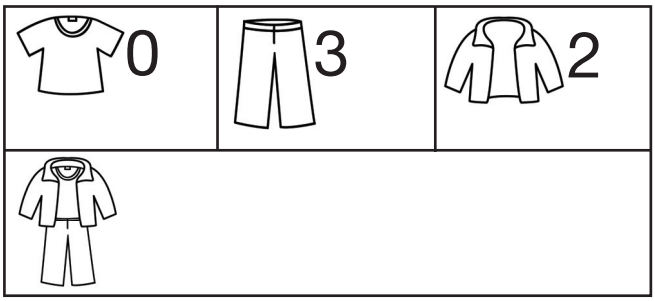


_____

**4.**

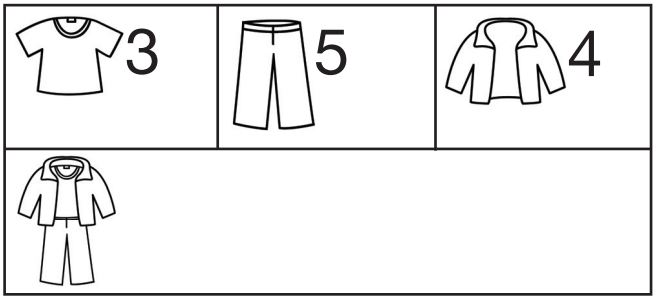


_____

Copyright © Kendall Hunt Publishing Company