Name _____ Date _____

Checking Pockets

Find the total number of pockets for each outfit. Then write a number sentence on the line.

1.

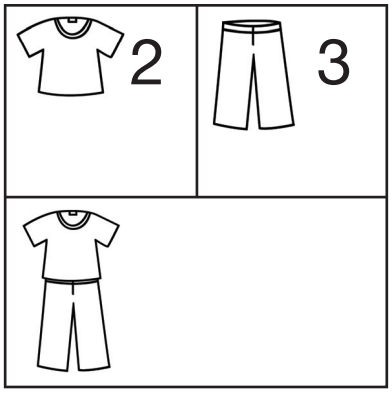

_____

2.

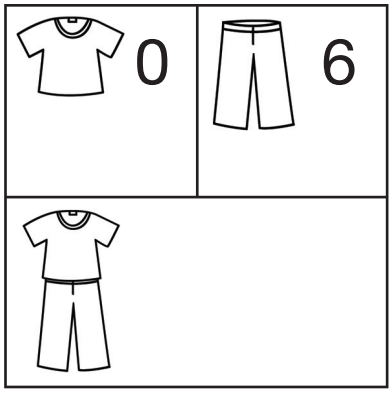

_____

3.

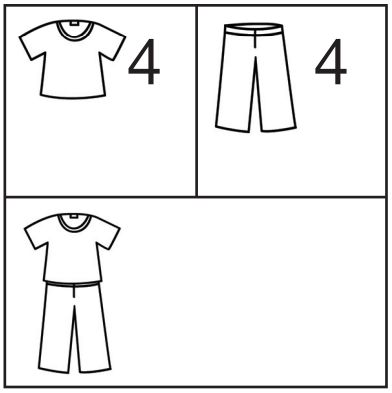

_____

4.

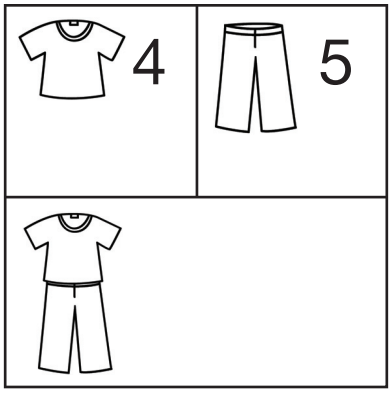

_____

5.

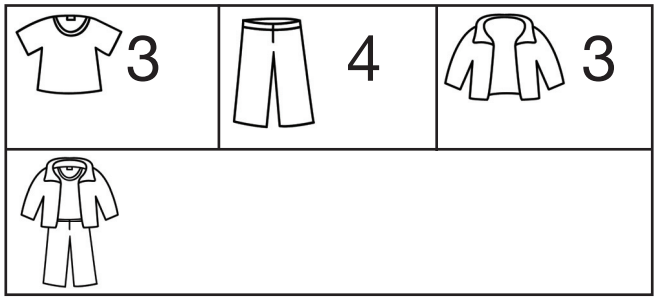

_____

Copyright © Kendall Hunt Publishing Company

Name _____ Date _____

6.

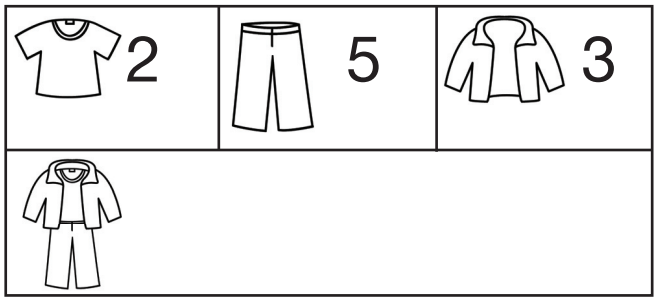

_____

7.

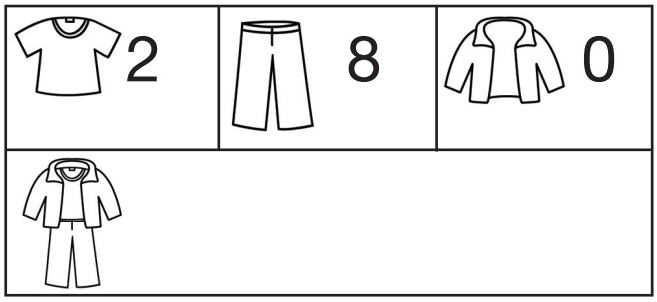

_____

8.

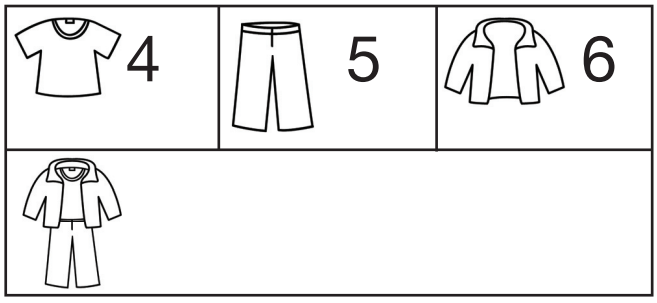

_____

Checking Pockets Feedback Box	Expectation	Check In	Comments
Solve addition problems using the counting-on strategy.	E5		
Show addition situations with number sentences.	E6		
Show addition word problems.	E7		

Copyright © Kendall Hunt Publishing Company