Name _____ Date _____

Showing Numbers in Many Ways

Show the number of cubes in each box in four other ways.

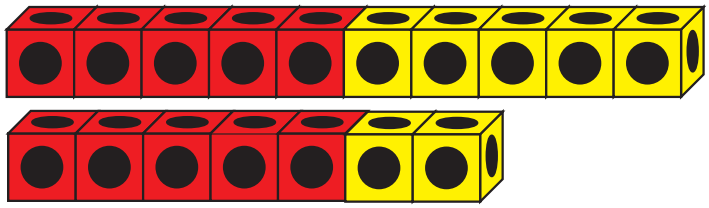

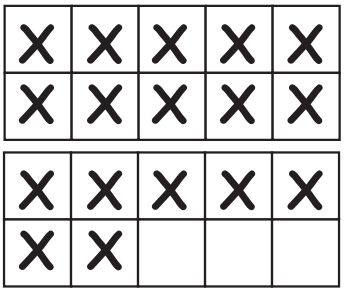

Ways to show 17

17

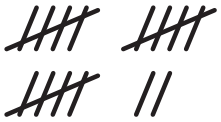

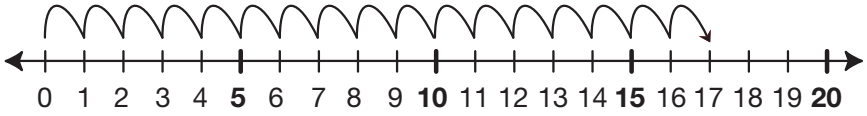

Tallies

1.

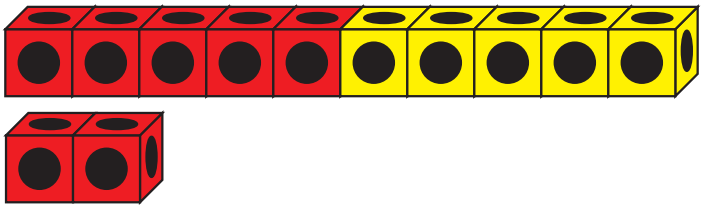

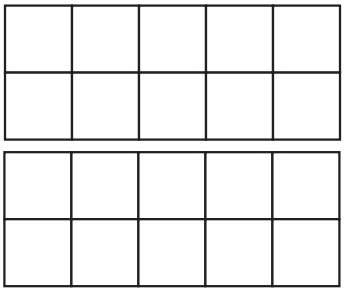

_____

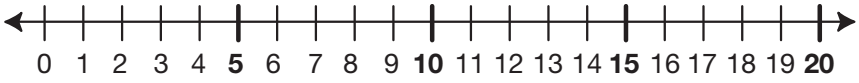

Tallies

Copyright © Kendall Hunt Publishing Company