Name _____ Date _____

F More or Less 3

1. Find two objects in the classroom that are close to twelve links long.
2. Find two objects that are less than twelve links long.
3. Find two objects that are more than twelve links long.

G What Do You Know About Squares?

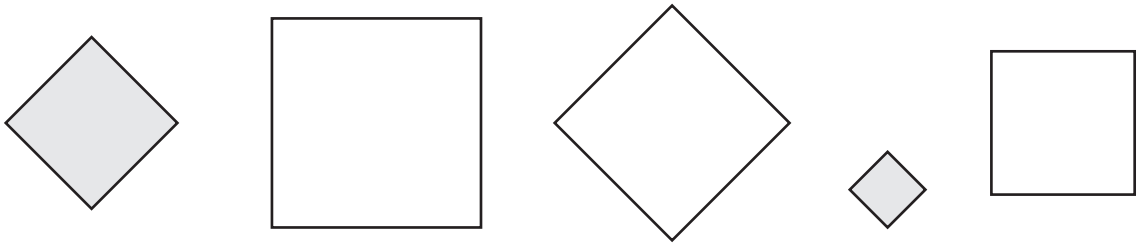

List all the things you know about squares.

H What Number? 3

1. What number follows ten?
2. What number comes just before ten?
3. What number follows twelve?
4. What number comes just before twelve?

Copyright © Kendall Hunt Publishing Company