Name _____ Date _____

Part 3 Pennies

1. Emily has 6 pennies. Show different ways Emily can place her 6 pennies into 2 pockets. Complete the table.

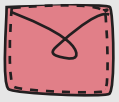 Pocket 1	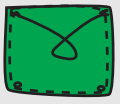 Pocket 2	Number Sentence
0¢	6¢	0¢ + 6¢ = 6¢

2. Sam has 5 pennies. Show different ways Sam can place his 5 pennies into 3 pockets.

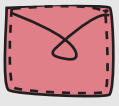 Pocket 1	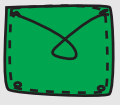 Pocket 2	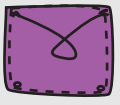 Pocket 3	Number Sentence
1¢	1¢	3¢	1¢ + 1¢ + 3¢ = 5¢

Copyright © Kendall Hunt Publishing Company