Name _____ Date _____

# Three Pockets and Ten Pennies Table

**How many ways can you arrange ten pennies in three pockets? Record as many ways as you can. Then write a number sentence for each one.**

| 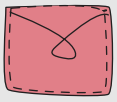 | 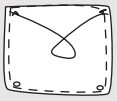 | 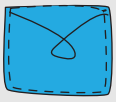 | Total Pennies | Number Sentence |
|---|---|---|---|---|
| 1 | 2 | 7 | 10 | 1 + 2 + 7 = 10 |
| | | | | |
| | | | | |
| | | | | |
| | | | | |
| | | | | |
| | | | | |
| | | | | |
| | | | | |
| | | | | |
| | | | | |

Copyright © Kendall Hunt Publishing Company