Name _____ Date _____

Cube Totals

For each problem, there are some cubes in a cup and some cubes outside the cup. Find the total number of cubes. Write a number sentence.

1.

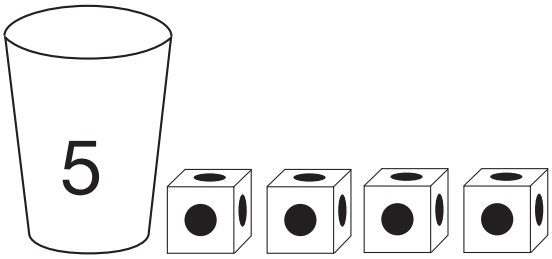

_____ + _____ = _____

2.

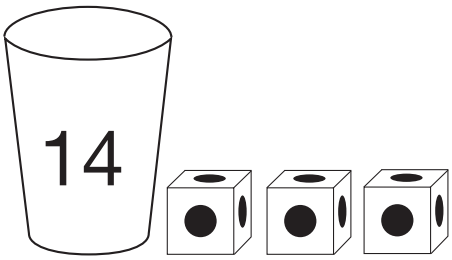

_____ + _____ = _____

3.

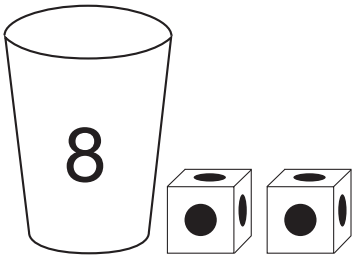

_____ + _____ = _____

4.

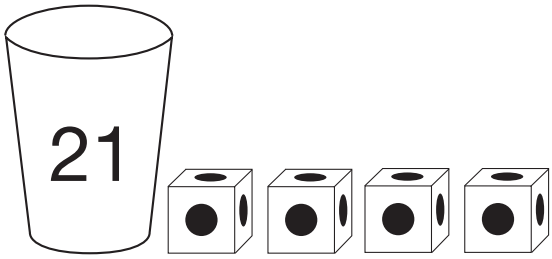

_____ + _____ = _____

5.

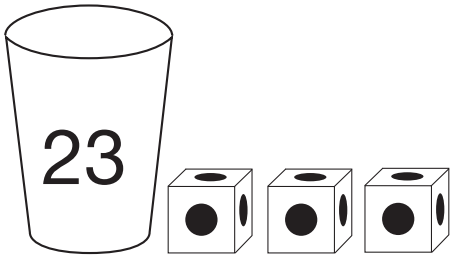

_____ + _____ = _____

6.

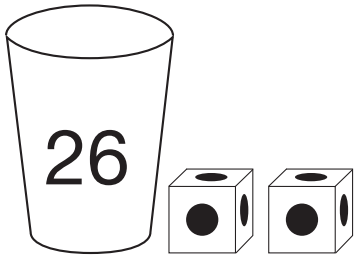

_____ + _____ = _____

Copyright © Kendall Hunt Publishing Company