Name _____ Date _____

Check-In: Question 3

3. Divide the cookies fairly. Draw cookies on the plates to show how many each person gets. Then draw the leftovers. Fill in the blanks in the sentence.

The total number of cookies is 10.

People	Number of Cookies on Each Plate	Leftovers	Words
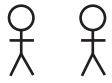	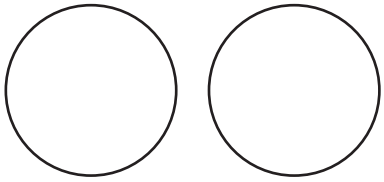		_____ groups of _____ and _____ left over
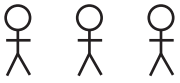	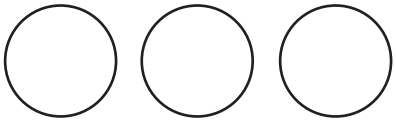		_____ groups of _____ and _____ left over
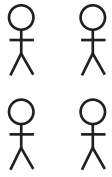			_____ groups of _____ and _____ left over
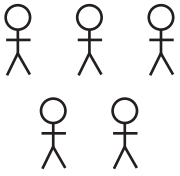	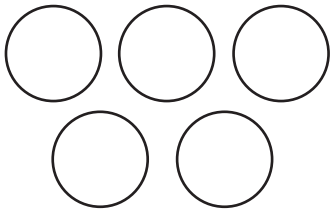		_____ groups of _____ and _____ left over
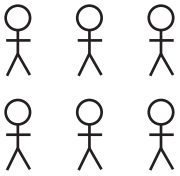	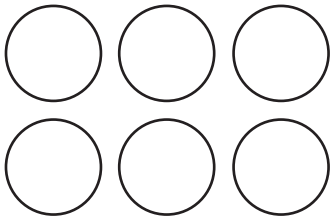		_____ groups of _____ and _____ left over

Copyright © Kendall Hunt Publishing Company