Name _____ Date _____

3.

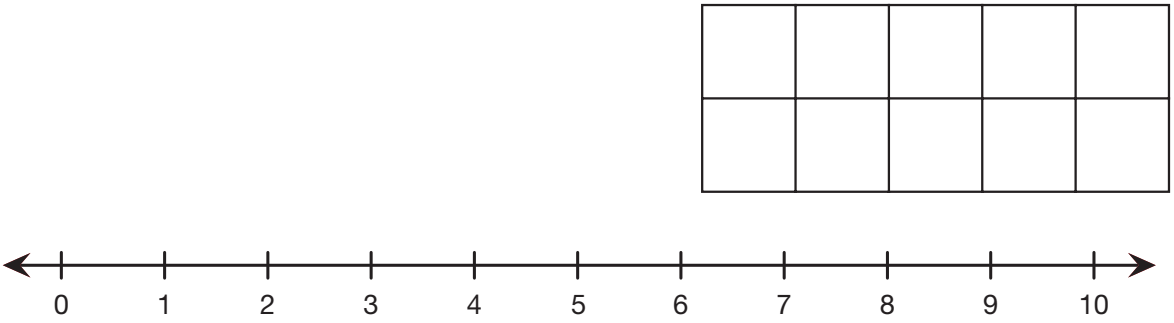

How many more _____ than _____ ?

A. Draw a picture of the two groups you are comparing.

B. Show or tell how to solve the problem.

C. Write a number sentence: _____

There are _____ more _____ than _____ .

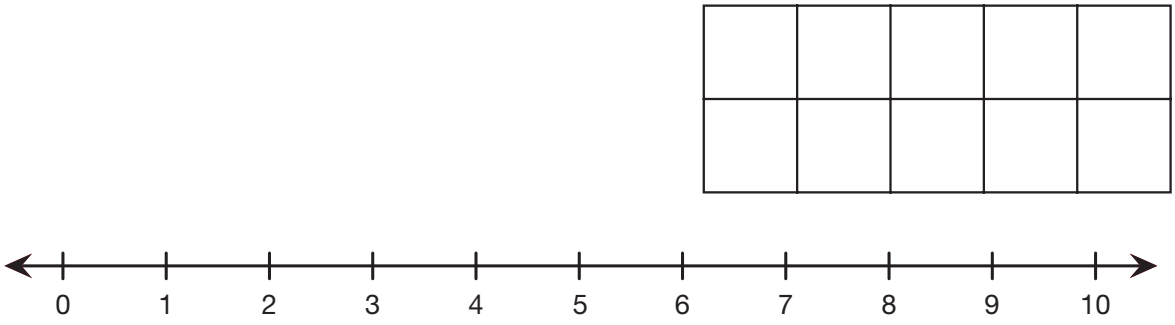

D. Show or tell how to solve the problem another way.

Copyright © Kendall Hunt Publishing Company