Name _____ Date _____

All about Ten

Fill in the ten frame and box diagram to show the two parts of ten. Write number sentences to match.

		Number Sentences
Ex.	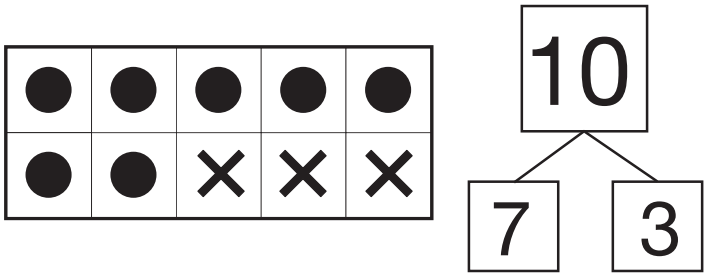	$7 + 3 = 10$ $10 = 3 + 7$
1.	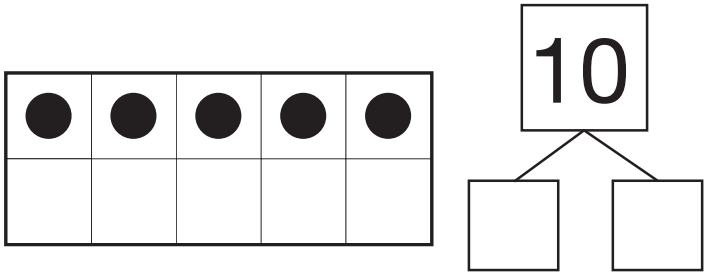	_____ _____
2.	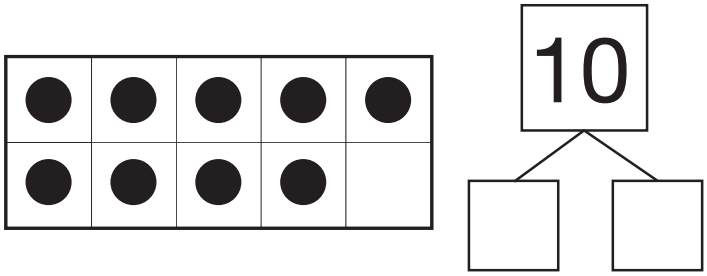	_____ _____
3.	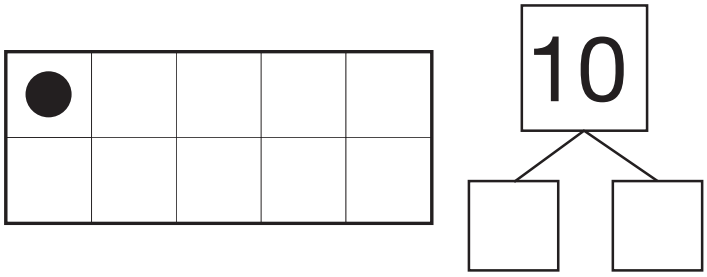	_____ _____

Copyright © Kendall Hunt Publishing Company

Name _____ Date _____

Number Sentences

4.

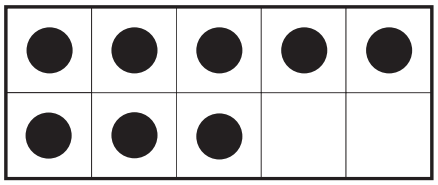

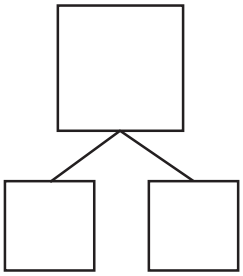

_____

_____

5.

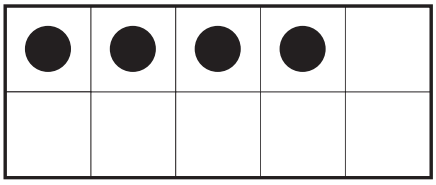

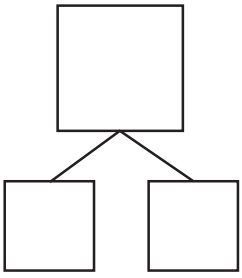

_____

_____

6.

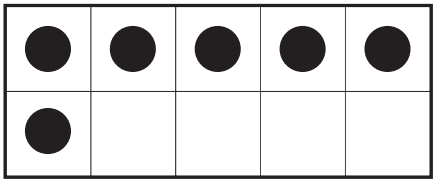

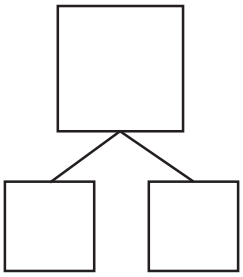

_____

_____

7.

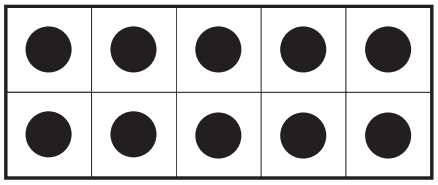

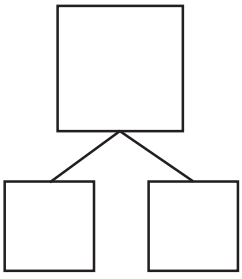

_____

_____

Copyright © Kendall Hunt Publishing Company