Name _____ Date _____

Taking Away at the Circus

Read the subtraction story. Draw a picture of the problem. Fill in the part-whole diagram and write a number sentence.

1.

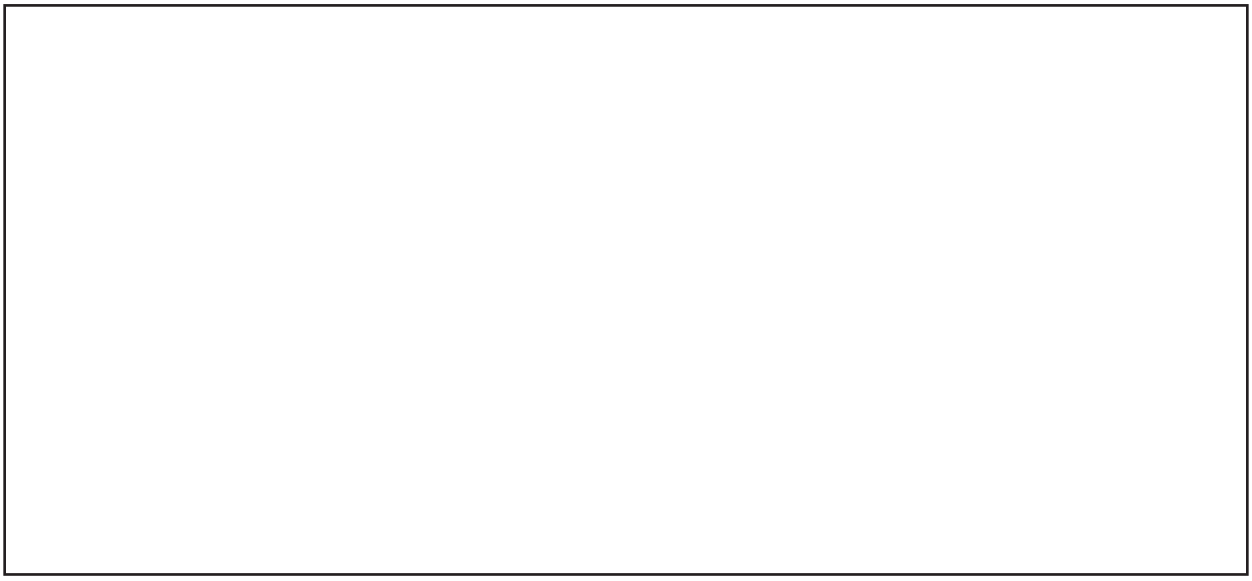

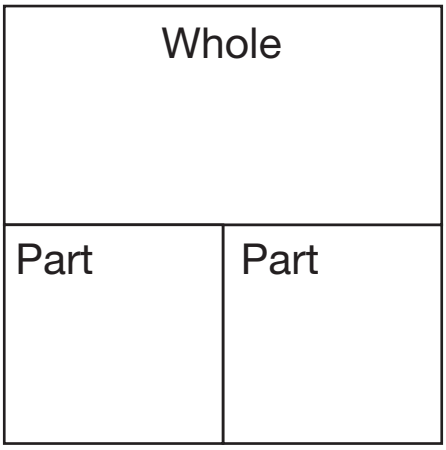

The monkey had 8 bananas. He ate 4 bananas. How many bananas were left?

Picture

_____

Copyright © Kendall Hunt Publishing Company

Name _____ Date _____

2. Look at the *At the Circus* page. Write your own subtraction story.

_____

_____

_____

_____

Picture

Whole	
Part	Part

_____

Copyright © Kendall Hunt Publishing Company