Name _____ Date _____

Number Line Problems

Solve each problem and write a number sentence. Show how you can use the number line to solve each problem.

1.

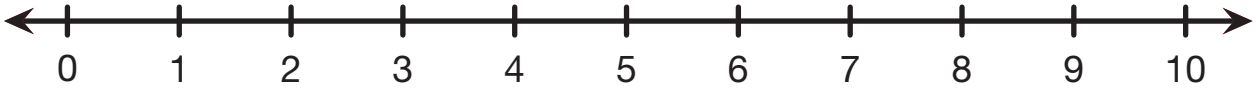

Frank had 10 balloons. Four floated away. How many balloons does Frank have now?

_____

2.

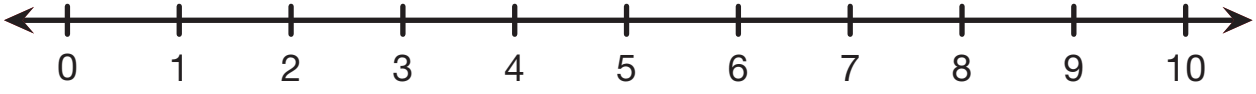

Grace had 9 toy cars. She lost some at the park. Now she has 5 cars. How many did she lose?

_____

Copyright © Kendall Hunt Publishing Company

Name _____ Date _____

3.

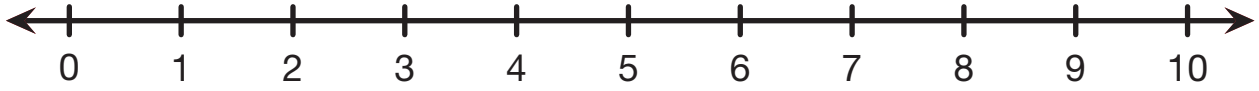

Ana had some pennies when she left home for school. She lost 3 on the way. Now she has only 5 pennies. How many pennies were in her pocket when she left home?

_____

4.

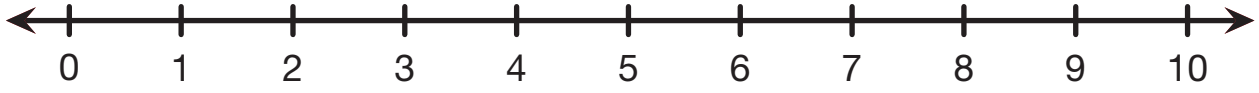

Romesh has 7 cousins. Five are boys. How many are girls?

_____

Copyright © Kendall Hunt Publishing Company