Name _____ Date _____

R Addition Facts

Solve and write a number sentence. Use connecting cubes or a number line.

A.

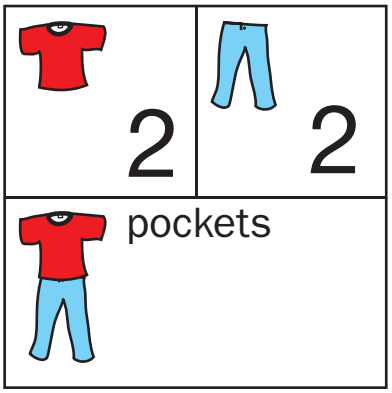

_____

B.

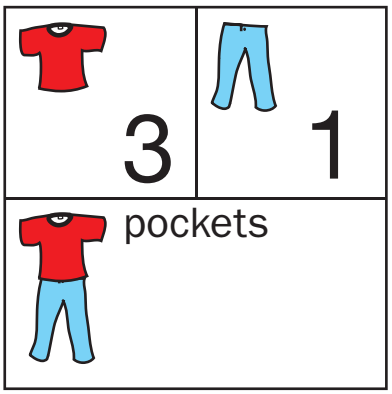

_____

C.

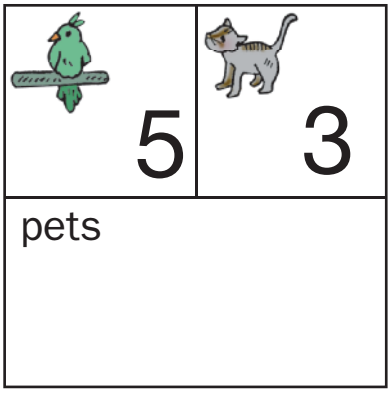

_____

D.

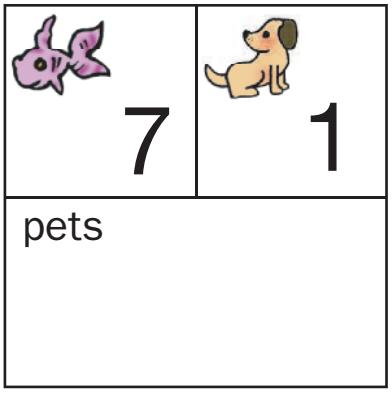

_____

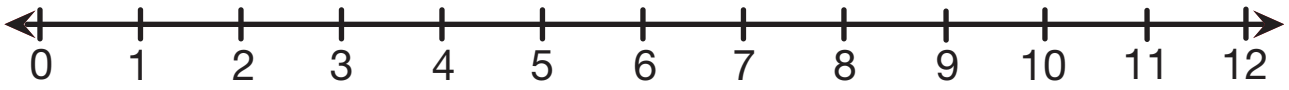

E. Show or tell how you solved Question C.

Copyright © Kendall Hunt Publishing Company