Name _____ Date _____

Tiles 2

What is the area of each shape?
Use square-inch tiles.

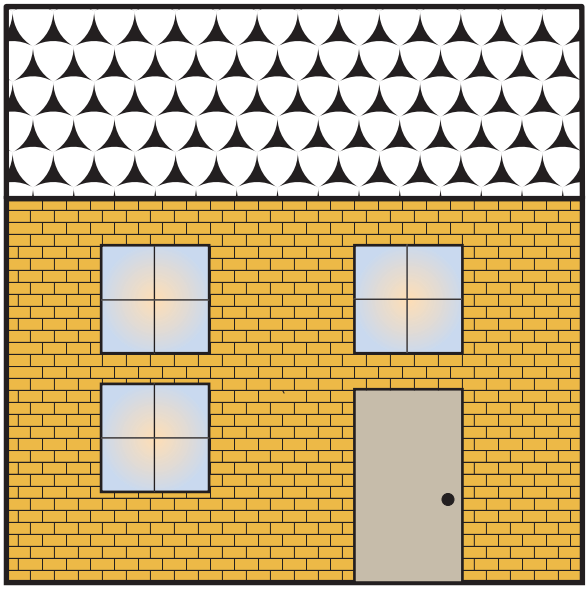

1. _____ square inches

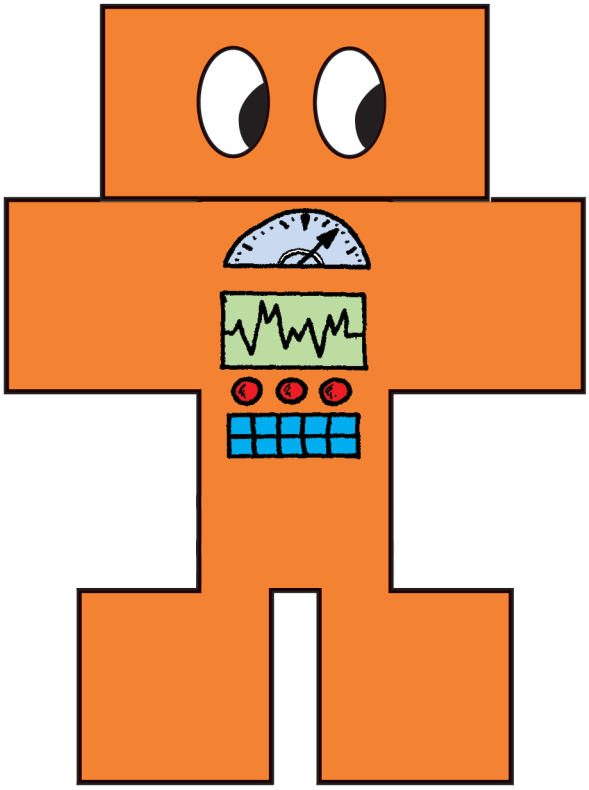

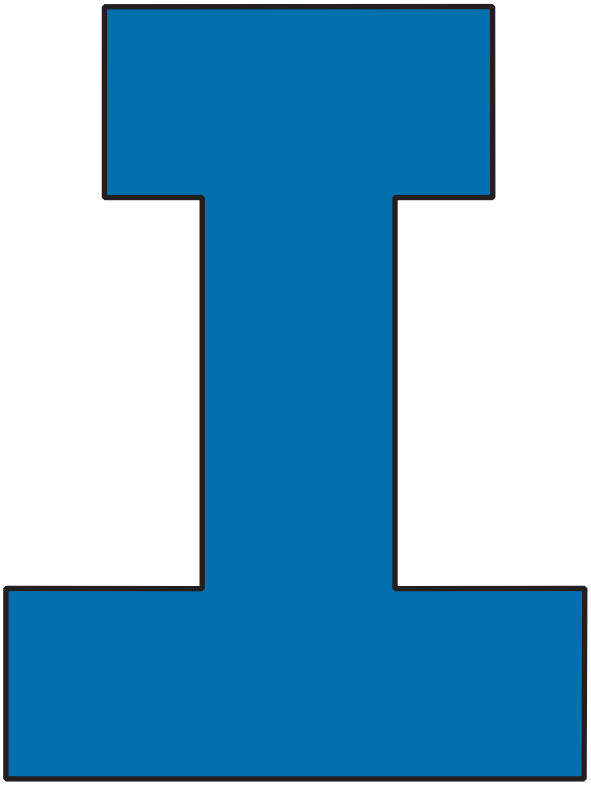

2. _____ square inches

3. _____ square inches

Copyright © Kendall Hunt Publishing Company

Name _____ Date _____

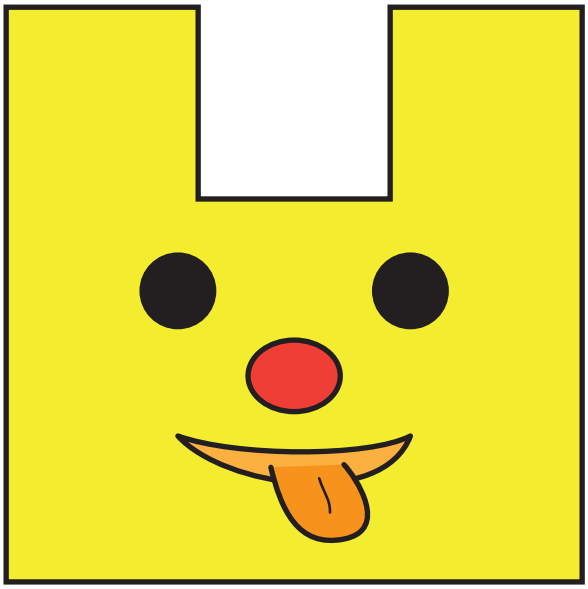

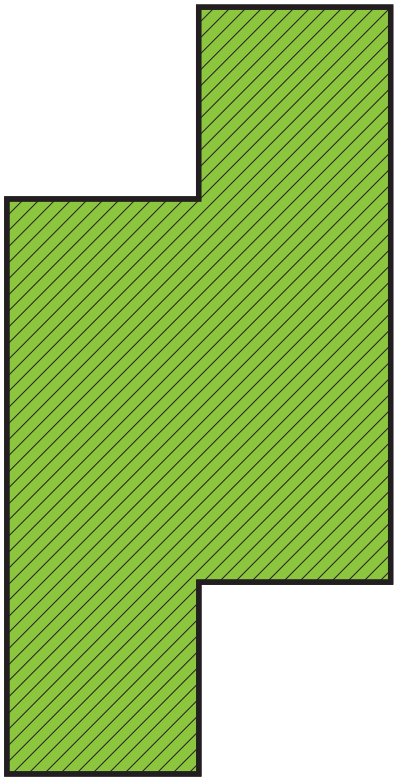

4. _____square inches

5. _____ square inches

6. Which two shapes have the same area? Show or tell how you know.

7. Which shape has an area larger than Shape 4?

Copyright © Kendall Hunt Publishing Company