Name _____ Date _____

Tiles 2

What is the area of each shape?
Use square-inch tiles.

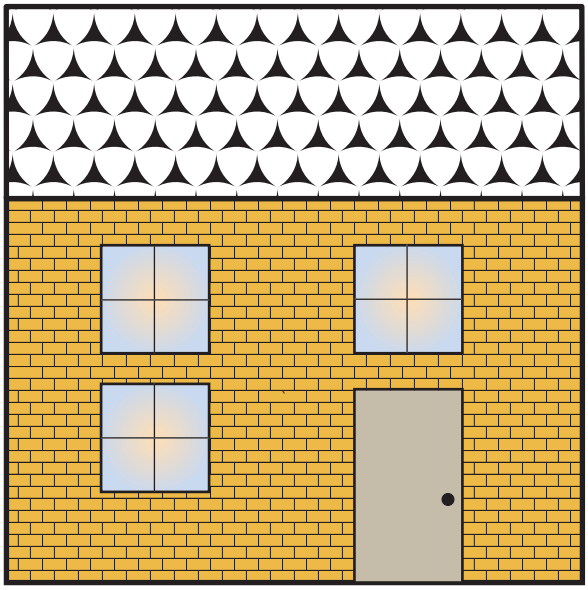

1.

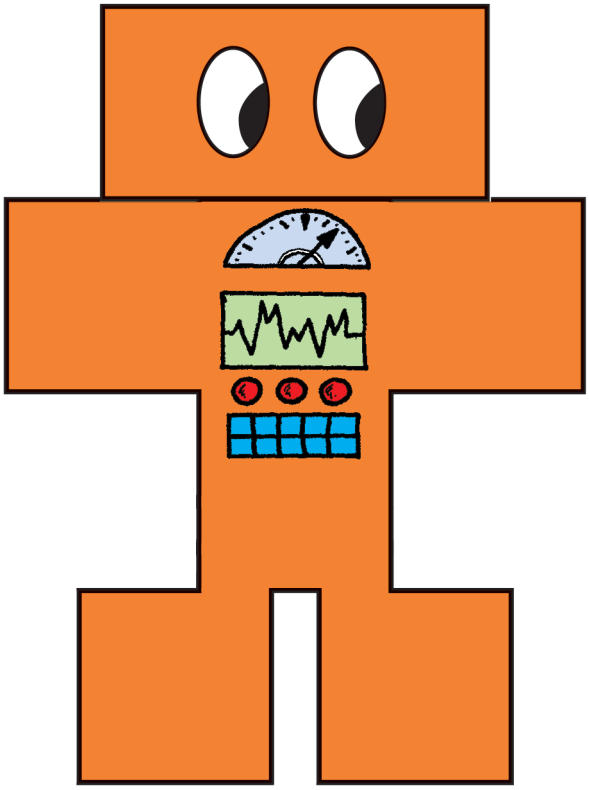

_____ square inches

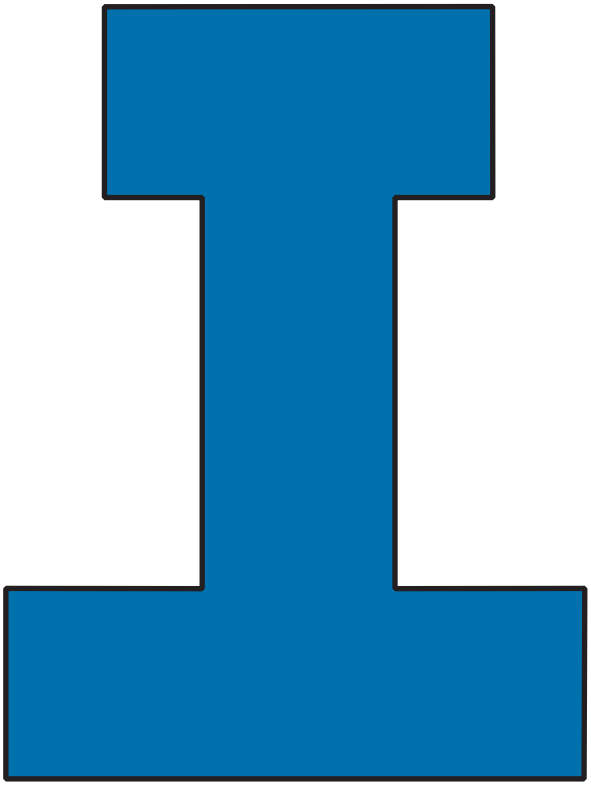

2. _____ square inches

3. _____ square inches

Copyright © Kendall Hunt Publishing Company