Name _____ Date _____

Find Area with Square Units

Find the area of each.

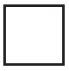

1 square unit

A.

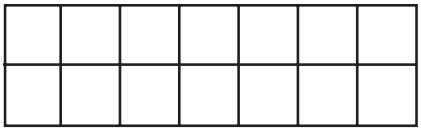

_____ square units

B.

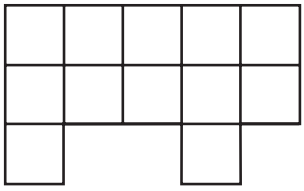

_____ square units

C.

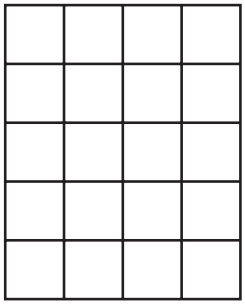

_____ square units

D.

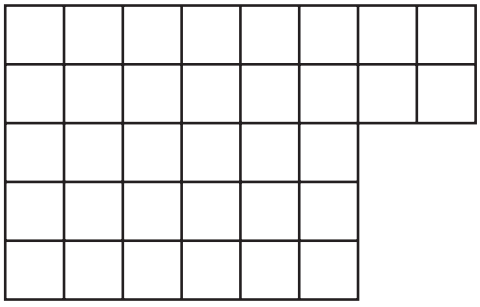

_____ square units

Copyright © Kendall Hunt Publishing Company