Student Activity Book

Compare to 10 Links (SAB p. 217)
Questions 1–3

Answers will vary

Name _____ Date _____

Compare to 10 Links

Measure an object with links. Complete each statement.

1. Greater than 10 links

The _____ is _____ links.

_____ links is greater than 10 links.

10 links is less than _____ links.

2. Less than 10 links

The _____ is _____ links.

_____ links is less than 10 links.

10 links is greater than _____ links.

3. Equal to 10 links

The _____ is 10 links.

_____ links is equal to 10 links.

Copyright © Kendall Hunt Publishing Company

Compare SAB • Grade 1 • Unit 8 • Lesson 5 217

Student Activity Book - Page 217

Copyright © Kendall Hunt Publishing Company

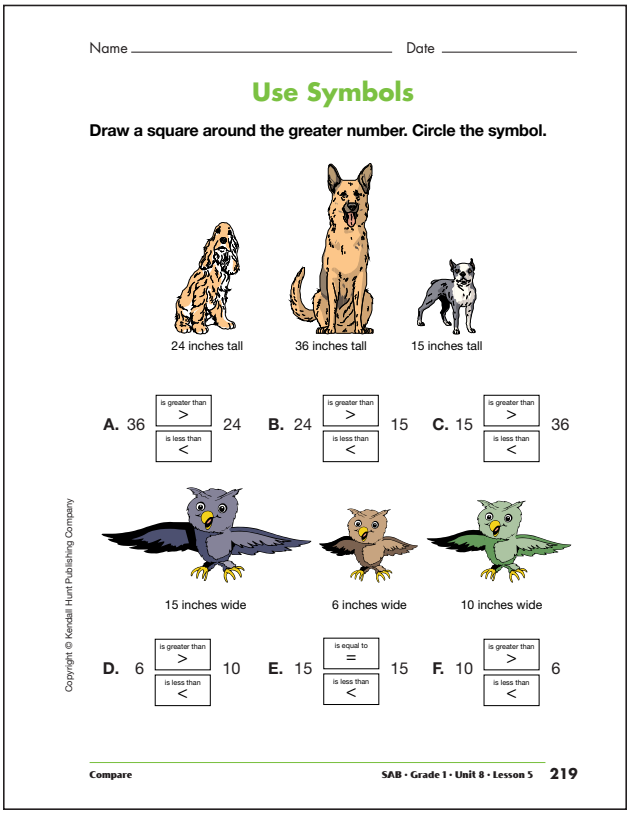

Name _____ Date _____

Use Symbols

Draw a square around the greater number. Circle the symbol.

24 inches tall — 36 inches tall — 15 inches tall

A. 36 [is greater than >] [is less than <] 24 **B.** 24 [is greater than >] [is less than <] 15 **C.** 15 [is greater than >] [is less than <] 36

15 inches wide — 6 inches wide — 10 inches wide

D. 6 [is greater than >] [is less than <] 10 **E.** 15 [is equal to =] [is less than <] 15 **F.** 10 [is greater than >] [is less than <] 6

Copyright © Kendall Hunt Publishing Company

Student Activity Book - Page 219

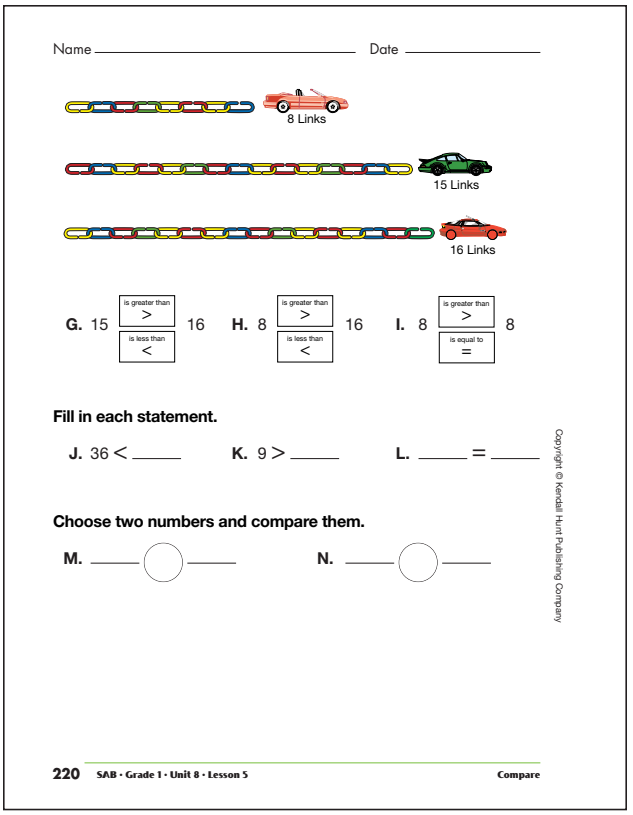

Name _____ Date _____

8 Links — 15 Links — 16 Links

G. 15 [is greater than >] [is less than <] 16 **H.** 8 [is greater than >] [is less than <] 16 **I.** 8 [is greater than >] [is equal to =] 8

Fill in each statement.

J. 36 < _____ **K.** 9 > _____ **L.** _____ = _____

Choose two numbers and compare them.

M. _____ ◯ _____ **N.** _____ ◯ _____

Copyright © Kendall Hunt Publishing Company

Student Activity Book - Page 220

Use Symbols (SAB pp. 219–220) Questions A–N

A. $\boxed{36} > 24$ **B.** $\boxed{24} > 15$ **C.** $15 < \boxed{36}$

D. $6 < \boxed{10}$ **E.** $15 = 15$ **F.** $\boxed{10} > 6$

G. $15 < \boxed{16}$ **H.** $8 < \boxed{16}$ **I.** $8 = 8$

J. Answers will vary.

K. Answers will vary.

L. Answers will vary.

M. Answers will vary.

N. Answers will vary.

Copyright © Kendall Hunt Publishing Company

Teacher Guide

Compare Numbers (TG)

Questions A–H

A. $\boxed{20} > 10$

B. $\boxed{14} < 18$

C. $\boxed{6} > 5$

D. $5 < \boxed{6}$

E. $3 = 3$

F. $9 < \boxed{19}$

G. $11 = 11$

H. Answers will vary.

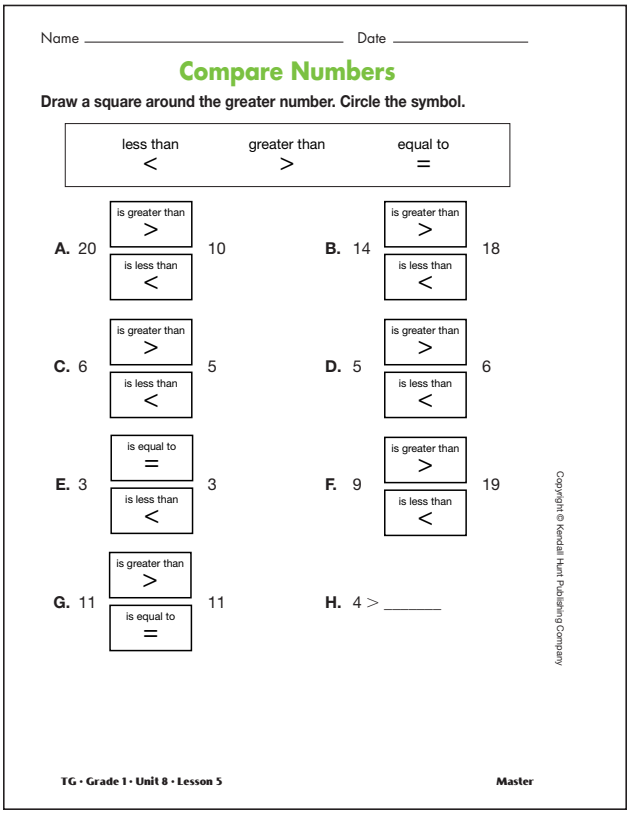

Name _____ Date _____

Compare Numbers

Draw a square around the greater number. Circle the symbol.

less than	greater than	equal to
<	>	=

A. 20 [is greater than >] [is less than <] 10

B. 14 [is greater than >] [is less than <] 18

C. 6 [is greater than >] [is less than <] 5

D. 5 [is greater than >] [is less than <] 6

E. 3 [is equal to =] [is less than <] 3

F. 9 [is greater than >] [is less than <] 19

G. 11 [is greater than >] [is equal to =] 11

H. 4 > _____

Copyright © Kendall Hunt Publishing Company

TG • Grade 1 • Unit 8 • Lesson 5 Master

Teacher Guide

Copyright © Kendall Hunt Publishing Company