Name _____ Date _____

Counting by Tens

Homework

Count by tens, starting with the number on top. Fill in the missing numbers. Then color the *100 Chart* on the back of this page.

yellow	green	orange	blue	red	purple
8	10	2	5	1	6
18					
28			25		
38					36
				51	

Copyright © Kendall Hunt Publishing Company

TG • Grade 1 • Unit 9 • Lesson 7 Homework Master

Teacher Guide

Name _____ Date _____

100 Chart

1	2	3	4	5	6	7	8	9	10
11	12	13	14	15	16	17	18	19	20
21	22	23	24	25	26	27	28	29	30
31	32	33	34	35	36	37	38	39	40
41	42	43	44	45	46	47	48	49	50
51	52	53	54	55	56	57	58	59	60
61	62	63	64	65	66	67	68	69	70
71	72	73	74	75	76	77	78	79	80
81	82	83	84	85	86	87	88	89	90
91	92	93	94	95	96	97	98	99	100

Copyright © Kendall Hunt Publishing Company

Master TG • Grade 1

Teacher Guide

Teacher Guide

Counting by Tens (TG)

yellow	green	orange	blue	red	purple
8	10	2	5	1	6
18	20	12	15	11	16
28	30	22	25	21	26
38	30	32	35	31	36
48	40	42	45	41	46
58	50	52	55	51	56
68	60	62	65	61	66
78	70	72	75	71	76
88	80	82	85	81	86
98	90	92	95	91	96

Copyright © Kendall Hunt Publishing Company

Part 2. Addition Facts (TG p. 1)

Responses will vary.

Jackie and Peter are both putting 5 and 3 together, so they are solving the same problem.

Name _____ Date _____

Unit 9: Home Practice

Part 1 Addition Flash Cards: Groups A and B

Take home your Addition Flash Cards: Groups A and B. Ask a family member to choose one flash card at a time for you to solve. Sort the flash cards into three piles: Facts I Know Quickly, Facts I Can Figure Out, and Facts I Need to Learn. Use the cards in the Facts I Know Quickly pile to circle the facts you know quickly on the *Addition Facts I Know* chart. Clip these cards together and place them back into the envelope. Practice the facts in the last two piles again.

Part 2 Addition Facts

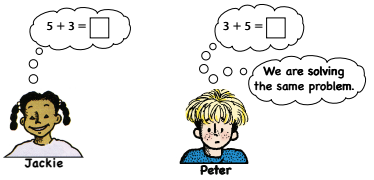

Do you agree with Peter? Explain. _____

Copyright © Kendall Hunt Publishing Company

Teacher Guide - Page 1

Part 3. Break Apart the Numbers (TG p. 2) Questions 1–5

1. 3

7	3
10	

2. 5

5	5	2
12		

3. 4

4	2	2
8		

4. 5

5	4
9	

5. 6

4	6	1
11		

Name _____ Date _____

Part 3 Break Apart the Numbers

Write the missing number in the number sentence. Complete each part-whole diagram to match the number sentence.

Number Sentence	Part-Whole Diagram
1. 10 = 7 + ☐	☐ ☐ / 10
2. 12 = 5 + ☐ + 2	☐ ☐ ☐ / 12
3. 8 = ☐ + 2 + 2	☐ ☐ ☐ / 8
4. 9 = ☐ + 4	☐ ☐ / 9
5. 11 = 4 + ☐ + 1	☐ ☐ ☐ / 11

Copyright © Kendall Hunt Publishing Company

Teacher Guide - Page 2

Copyright © Kendall Hunt Publishing Company