Name _____ Date _____

Counting Beans

Shannon and Ana were counting beans for a lab. The fire alarm rang and they left their work on their desk. They left a data table and some beans that they had started to count. The girls had used ten frames to group the beans by tens.

Kind of Bean	Number of Beans
pinto	52
lima	

1. How many full ten frames did they use to group the pinto beans? How many ones were left over?

_____ full ten frames and _____ ones left over

2.

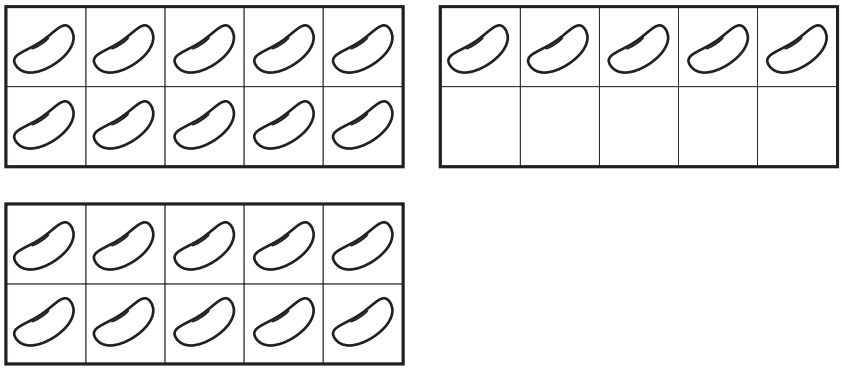

They grouped the lima beans in ten frames.

How many lima beans did the girls count? _____
Explain how you know on the back of this sheet of paper.

Copyright © Kendall Hunt Publishing Company