Name _____ Date _____

Counting Groups and Leftovers

Homework

Dear Family Member:

In class, students are studying the "teen" numbers. Help your child identify the number of groups of ten, ones left over, and the total number shown in each drawing.

Thank you.

1.

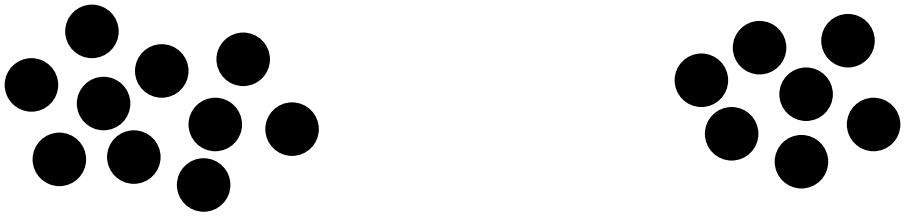

1 group of 10 and 7 ones left over is _____.

2.

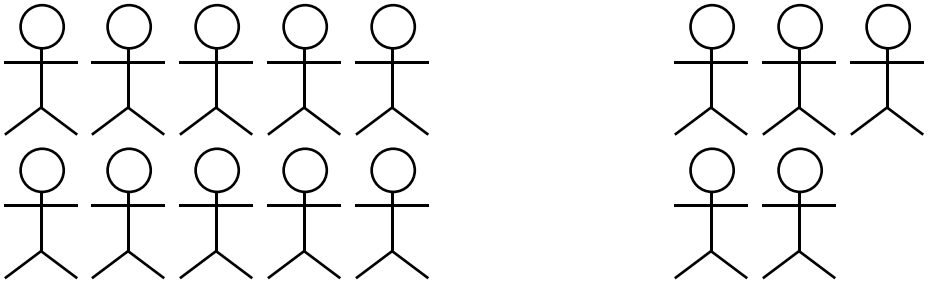

1 group of 10 and 5 ones left over is _____.

3.

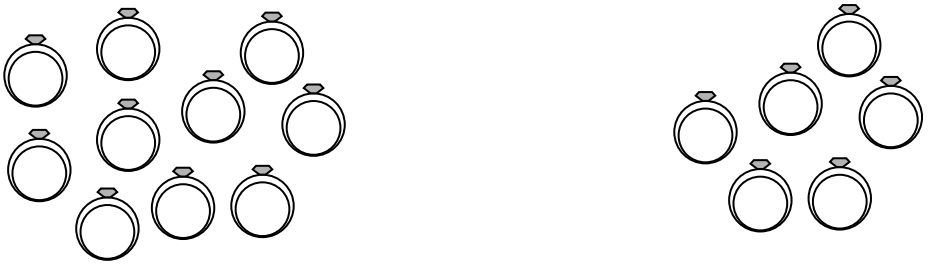

16 is _____ group of ten and _____ ones left over.

Copyright © Kendall Hunt Publishing Company

Name _____ Date _____

4.

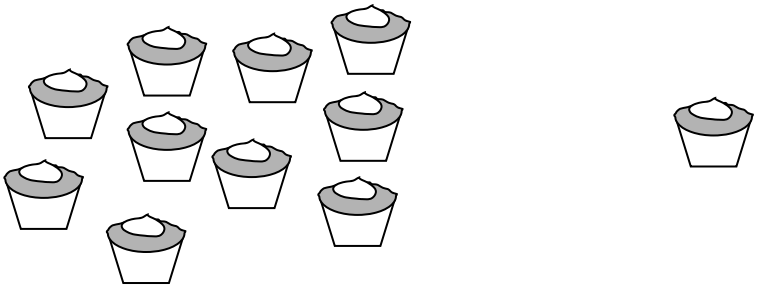

_____ group of 10 and _____ more is _____.

5.

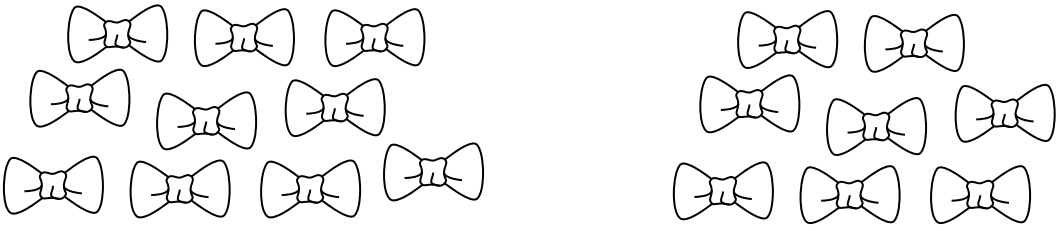

_____ group of 10 and _____ more is _____.

6.

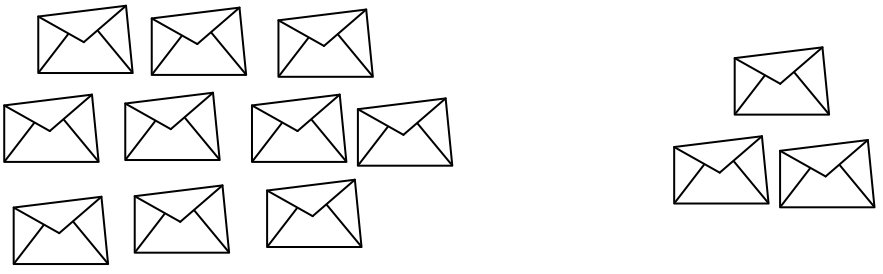

_____ group of 10 and _____ more is _____.

Copyright © Kendall Hunt Publishing Company