Name _____ Date _____

Telling Time

Circle the time shown on each clock.

1.

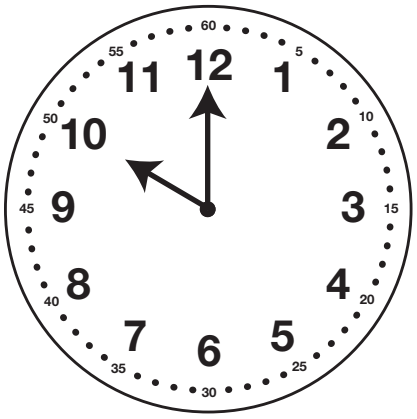

10:00 10:30

2.

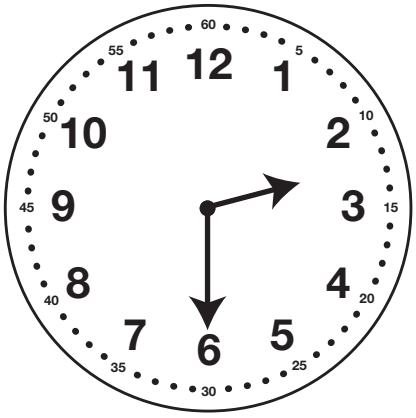

2:00 2:30

Fill in the missing hour for the time shown on each clock.

3.

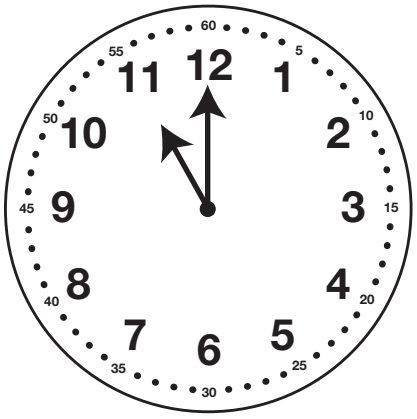

_____:00

4.

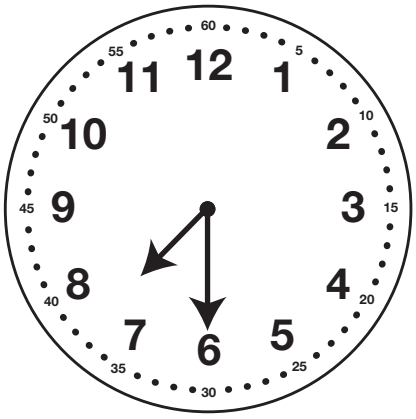

_____:30

Copyright © Kendall Hunt Publishing Company