Name _____ Date _____

B Ten Frames and Doubles

Solve and write a number sentence for each.

A.

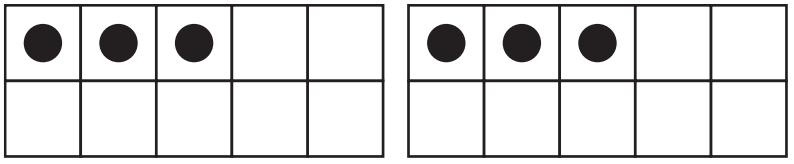

_____

B.

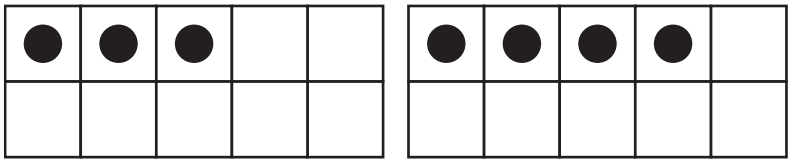

_____

C.

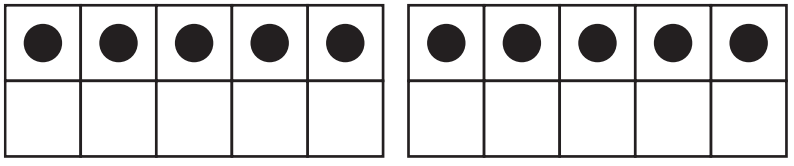

_____

D.

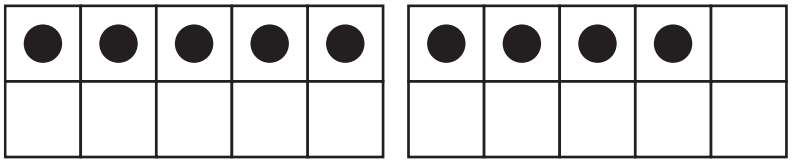

_____

E.

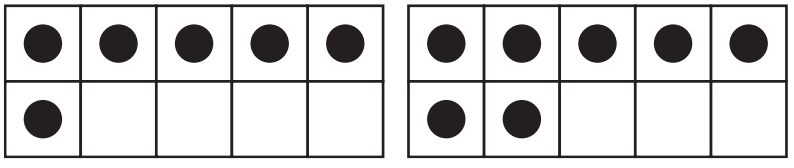

_____

F. Tell how you can solve Question D without counting.

Copyright © Kendall Hunt Publishing Company