Name _____ Date _____

	Problem	Ten Frames	Number of Groups of 10	Number of Ones Left Over	Sum
C.	9 + 5				
D.	9 + 3				
E.	9 + 7				

Copyright © Kendall Hunt Publishing Company