Copyright © Kendall Hunt Publishing Company

Name _____ Date _____

Making Ten

Use the ten frames to make ten to solve the problems.

	Problem	Ten Frames	Number of Groups of 10	Number of Ones Left Over	Sum
A.	8 + 4				
B.	7 + 5				
C.	6 + 5				

Name _____ Date _____

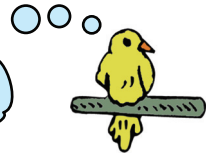

Hint: You can use turn-around facts.

	Problem	Ten Frames	Number of Groups of 10	Number of Ones Left Over	Sum
D.	4 + 7				
E.	6 + 8				
F.	8 + 5				

Copyright © Kendall Hunt Publishing Company