Name _____ Date _____

Making Ten with Larger Numbers

Use the ten frames to make ten to solve the problems.

	Problem	Ten Frames	Number of Groups of 10	Number of Ones Left Over	Sum
A.	18 + 4				
B.	17 + 5				

Copyright © Kendall Hunt Publishing Company

Name _____ Date _____

	Problem	Ten Frames	Number of Groups of 10	Number of Ones Left Over	Sum
C.	16 + 5				
D.	13 + 9				

Copyright © Kendall Hunt Publishing Company

Name _____ Date _____

	Problem	Ten Frames	Number of Groups of 10	Number of Ones Left Over	Sum
E.	22 + 8				
F.	14 + 8				

Copyright © Kendall Hunt Publishing Company