Name _____ Date _____

Nan and Bert Problems

Show or tell how to solve each problem. Write a number sentence. Use cubes, a number line, or ten frames. You may also draw a picture.

1.

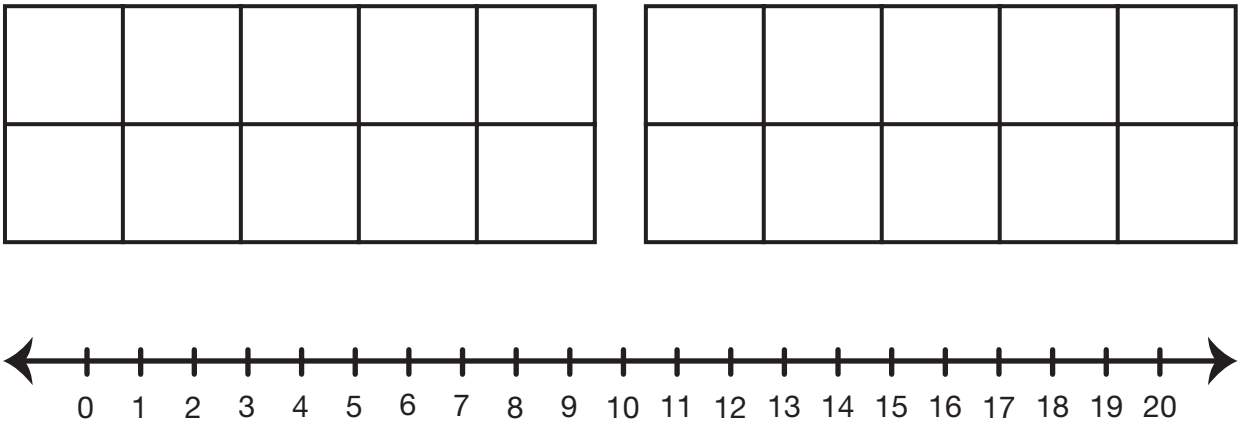

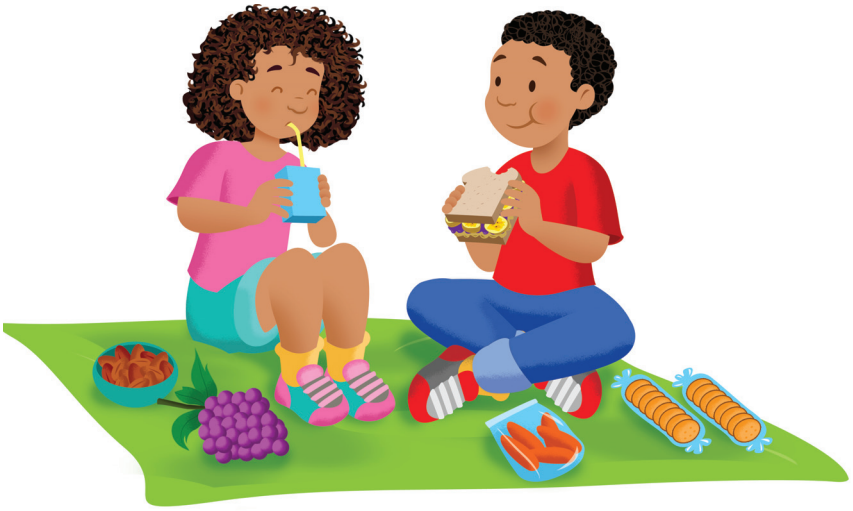

Nan and Bert went on a picnic at the lake. Nan ate 9 grapes and Bert ate 5. How many did they eat altogether?

Number sentence _____

Copyright © Kendall Hunt Publishing Company