Name _____ Date _____

2.

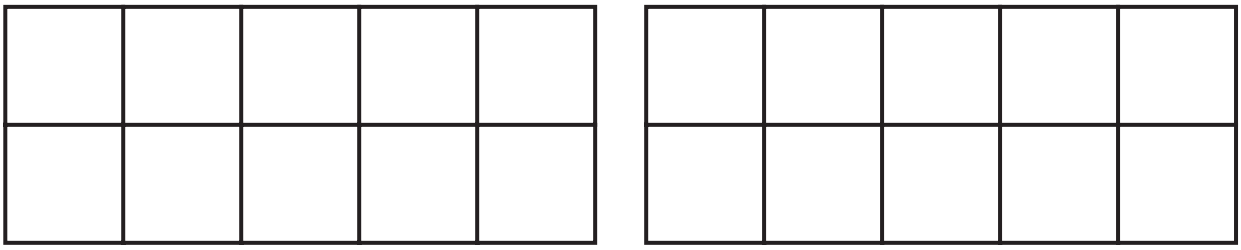

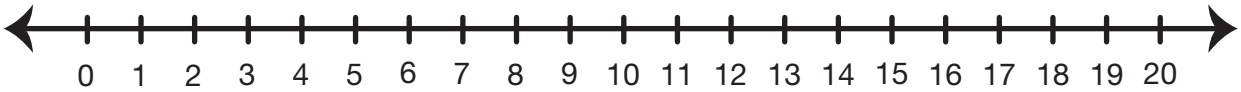

Grandma packed 15 baby carrots. Nan and Bert ate them all. If Nan ate 7, how many did Bert eat?

Number sentence _____

3.

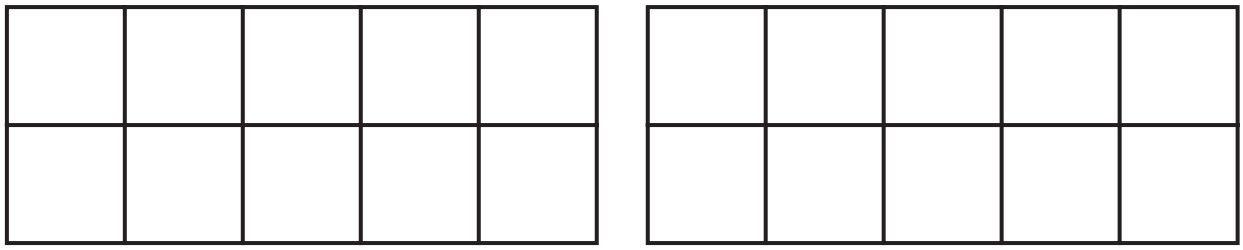

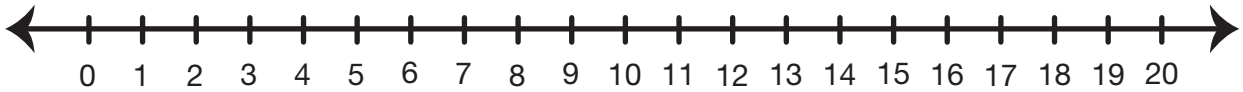

Grandma's ticket to the zoo cost $6. Nan and Bert's each cost $4. How much did all 3 tickets cost?

Number sentence _____

Copyright © Kendall Hunt Publishing Company