Name _____ Date _____

More Nan and Bert Problems

Show or tell how to solve each problem. Write a number sentence. Use cubes, a number line, or ten frames. You may also draw a picture.

Check-In: Questions 1–3

1.

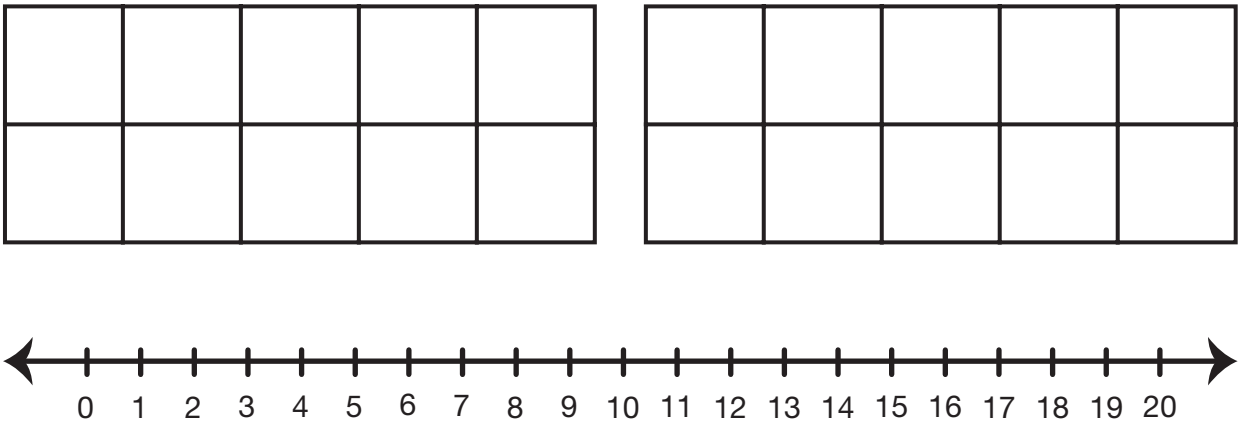

At the zoo, Bert counted 9 turtles on one rock. Nan counted 5 in the water. How many turtles did they count?

Number sentence _____

Copyright © Kendall Hunt Publishing Company

Name _____ Date _____

2.

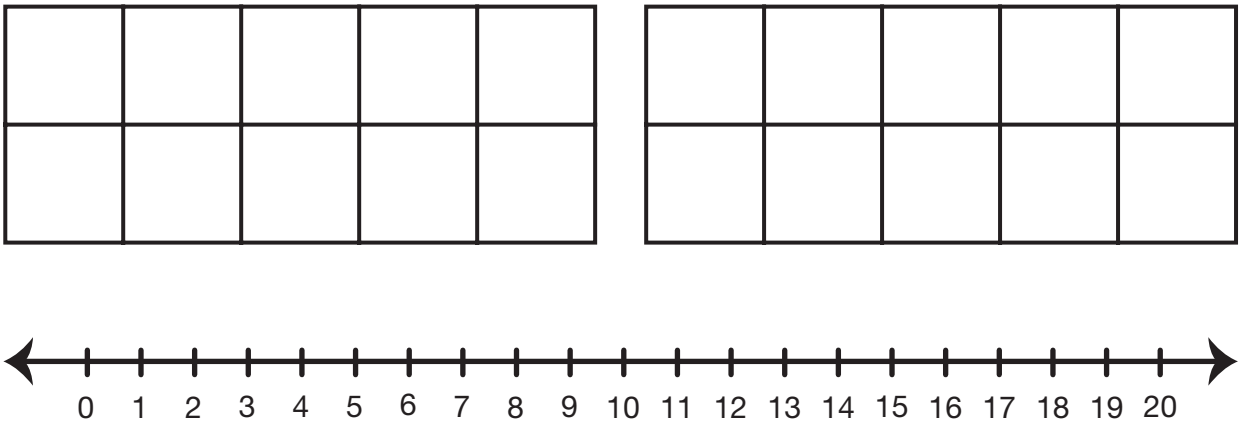

Nan swam in the lake for 11 minutes. Bert swam for 8 minutes.

Who swam longer? _____

How much longer? _____

Number sentence _____

Copyright © Kendall Hunt Publishing Company

Name _____ Date _____

3.

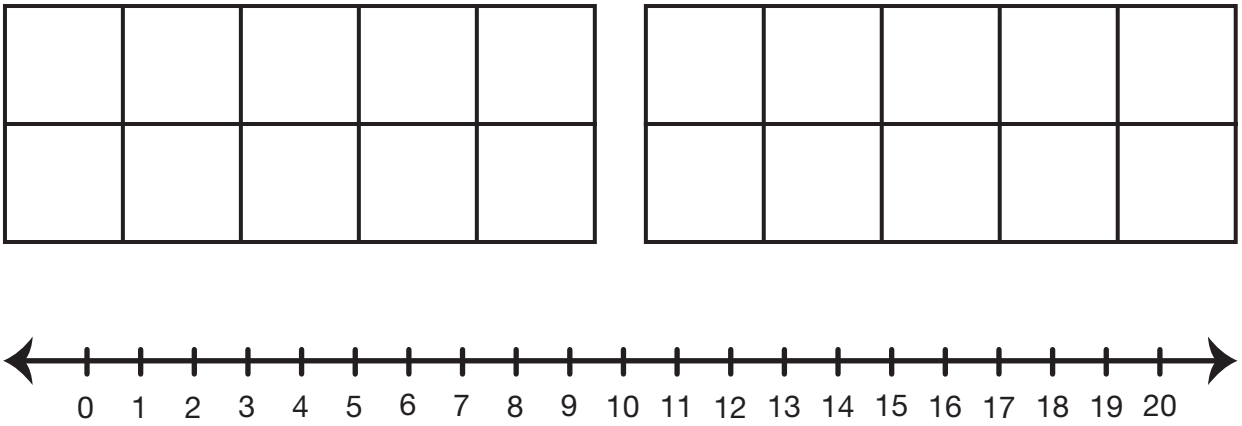

Nan and Bert each ate 7 nuts on the picnic. How many did they eat altogether?

Number sentence _____

Copyright © Kendall Hunt Publishing Company

More Nan and Bert Problems Check-In: Questions 1–3 Feedback Box	Expectation	Check In	Comments
Use mental math strategies and reasoning strategies to solve addition problems with sums between 10 and 20.	E5		
Use strategies that apply the properties of addition to solve addition problems.	E6		