Name _____ Date _____

More Nan and Bert Problems

Show or tell how to solve each problem. Write a number sentence. Use cubes, a number line, or ten frames. You may also draw a picture.

Check-In: Questions 1–3

1.

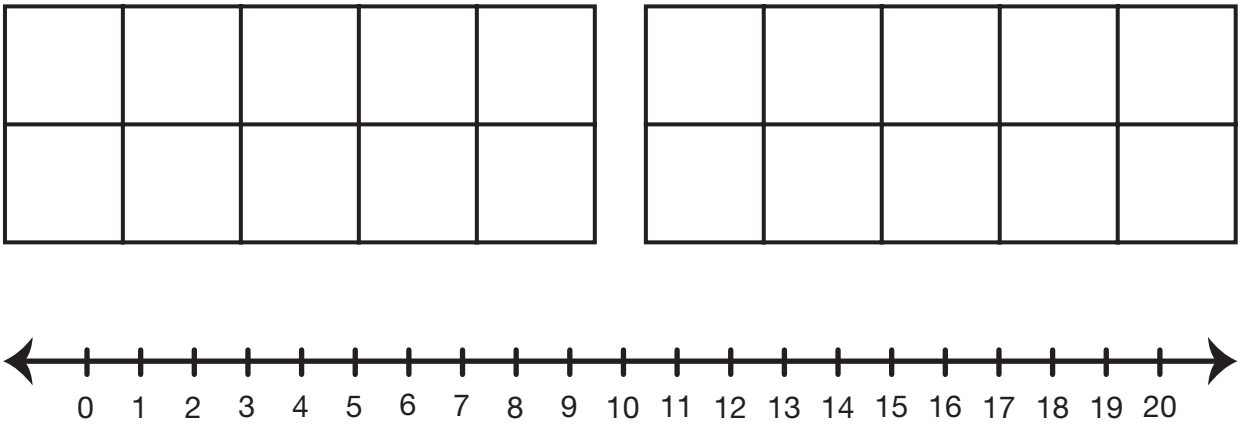

At the zoo, Bert counted 9 turtles on one rock. Nan counted 5 in the water. How many turtles did they count?

Number sentence _____

Copyright © Kendall Hunt Publishing Company