Name _____ Date _____

Compare Two Groups

For each problem, write a number sentence and draw a box around the answer. Show or tell how you solved each problem.

1.

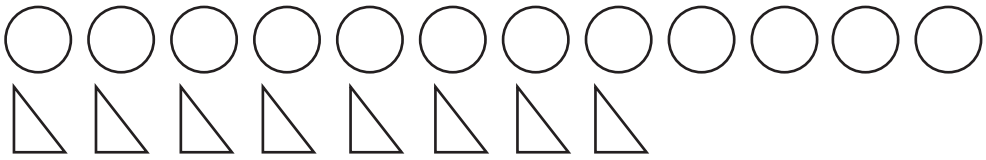

How many more ◯ than ◺ ?

Number sentence _____

2. How many more 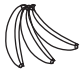 than 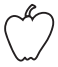 ?

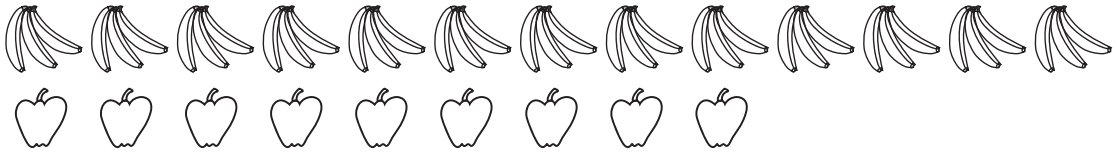

Number sentence _____

3. How many more 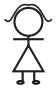 than 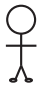 ?

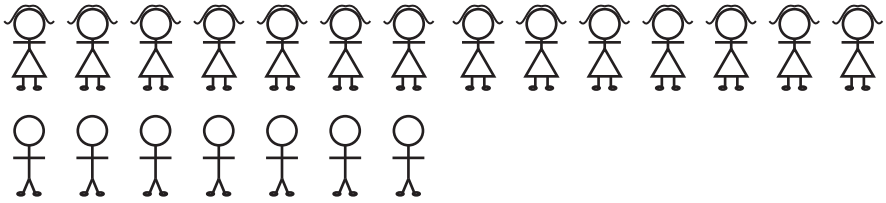

Number sentence _____

Copyright © Kendall Hunt Publishing Company

Name _____ Date _____

4. How many more 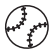 than 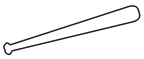 ?

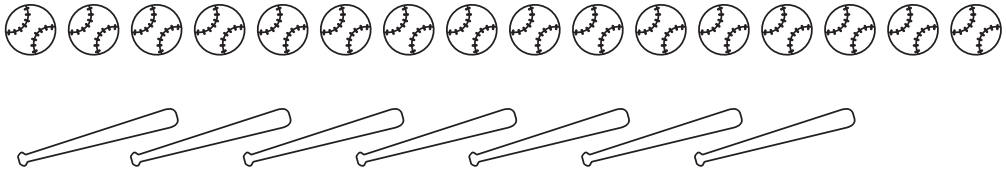

Number sentence _____

5. How many more X than ◯ ?

XXXXXXXXXXX

◯◯◯

Number sentence _____

6. How many more 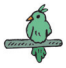 than 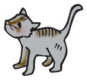 ?

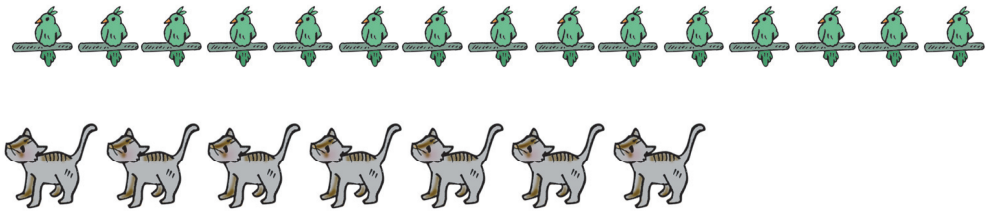

Number sentence _____

Copyright © Kendall Hunt Publishing Company