Name _____ Date _____

Part 5 Making Ten

Show how to solve each problem on ten frames.

1. Keenya had 6 quarters. Her aunts gave her 8 more to buy hair ties. How many quarters did Keenya have altogether?

Number sentence: _____

2. Ming's sister has 8 toy cars. Ming has 5 more than his sister. How many cars does Ming have?

Number sentence: _____

Copyright © Kendall Hunt Publishing Company