Copyright © Kendall Hunt Publishing Company

Name _____ Date _____

More Grace and Jerome Problems

Homework

Dear Family Member:

Grace and Jerome like to collect things. Help your child solve each problem about their collections. Your child should write a number sentence for each. He or she may use counters (pennies or beans), the number line, or ten frames. A picture or diagram may also help. Thank you.

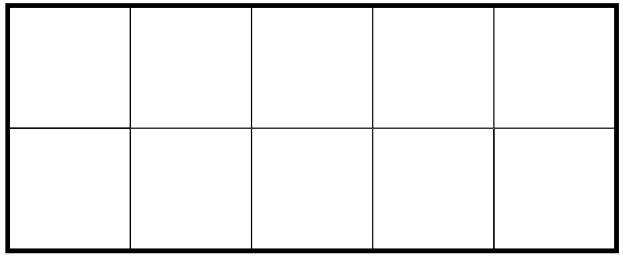

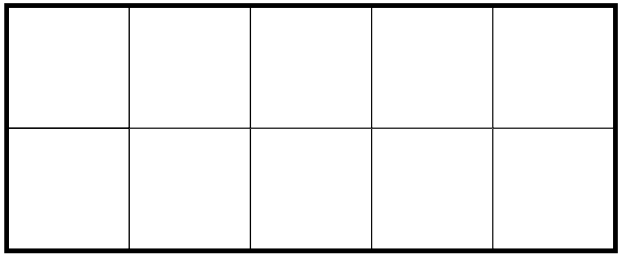

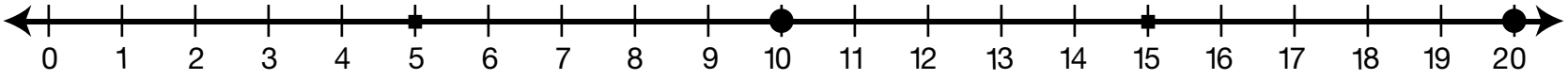

1. Grace and Jerome have 9 bugs in their insect collection. If they find 3 more, how many will they have?

Number Sentence: _____

Copyright © Kendall Hunt Publishing Company

Name _____ Date _____

2. Grace has 4 rocks. Jerome has 8. How many do they have altogether? Show or tell how you know.

Number Sentence: _____

3. Grace has 7 baseball cards. Jerome has 5.

A. Who has more? _____

B. How many more? _____

Number Sentence: _____

C. How many cards do they have altogether? _____

Number Sentence: _____