Name _____ Date _____

Compare Ruffy and the Snake

Ruffy and the snake are made from cubic units.

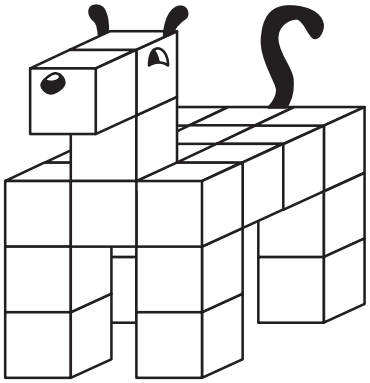

Ruffy

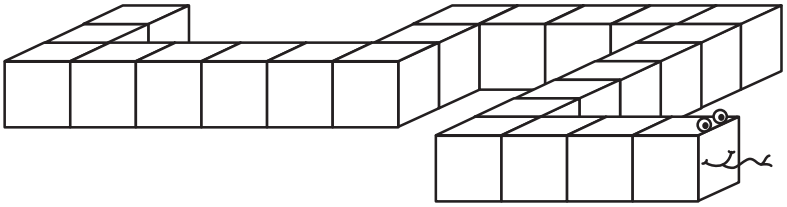

The Snake

1. Look at the pictures of Ruffy and the snake. Which one has a larger volume? Explain your thinking.

2. Use connecting cubes to build a model of the snake.

A. The snake has a volume of _____.

B. Show or tell how you found your answer.

Copyright © Kendall Hunt Publishing Company

Name _____ Date _____

3. Build a cube model of Ruffy. Look at the different views.

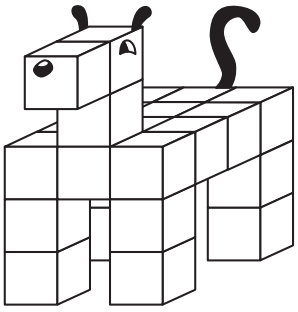

Front

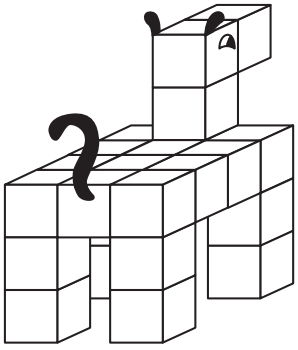

Back

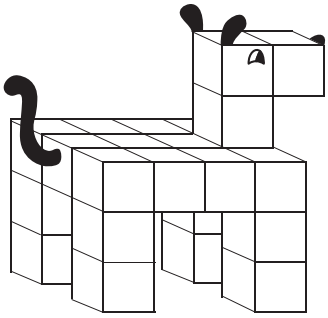

Side 1

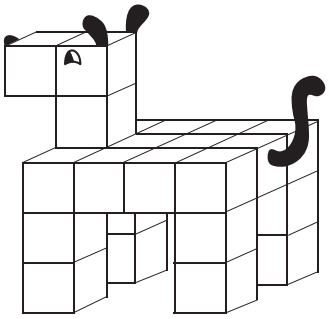

Side 2

A. Ruffy has a volume of _____.

B. Show or tell how you found your answer.

4. A. How are Ruffy and the snake the same?

B. How are they different?

Copyright © Kendall Hunt Publishing Company