Name _____ Date _____

Digital and Analog Clocks

1.

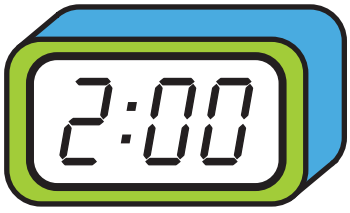

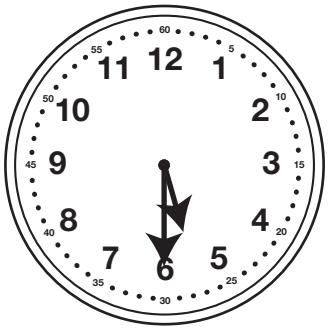

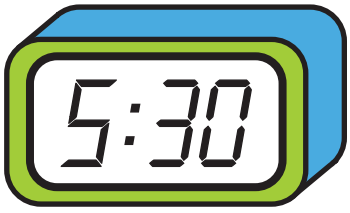

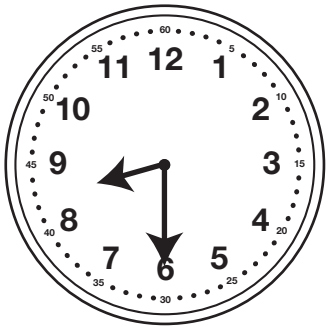

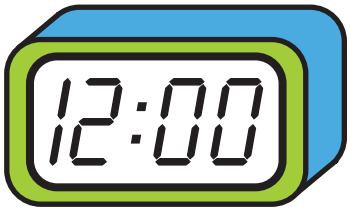

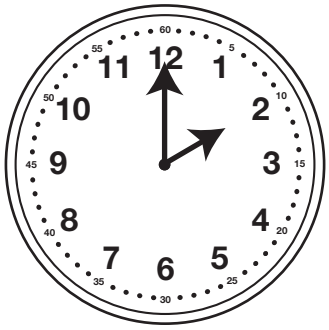

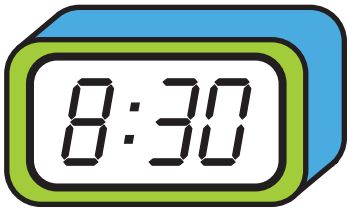

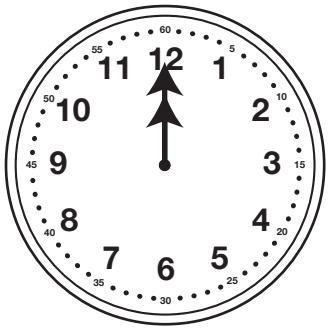

Draw a line from each digital clock to the analog clock that shows the same time.

Copyright © Kendall Hunt Publishing Company

Name _____ Date _____

Check-In: Questions 2–3

2. Draw the hour and minute hand on the analog clock to match the time shown on the digital clock.

A.

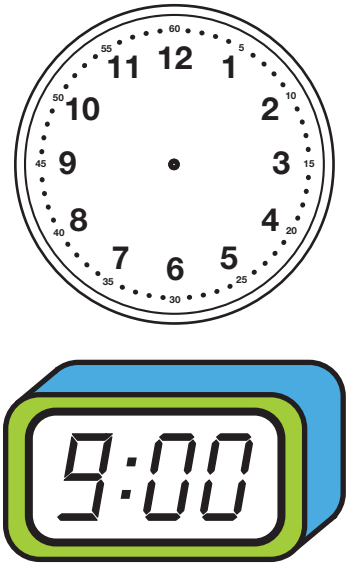

B.

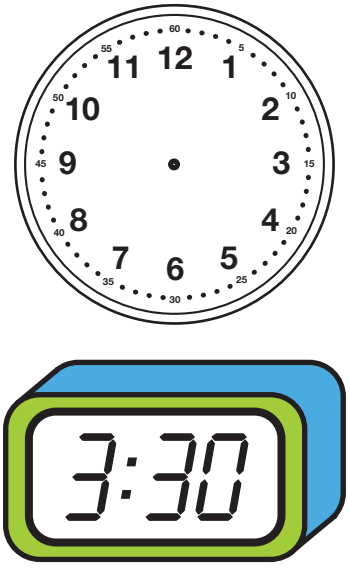

3. Write the time on the digital clock face to match the time shown on the analog clock.

A.

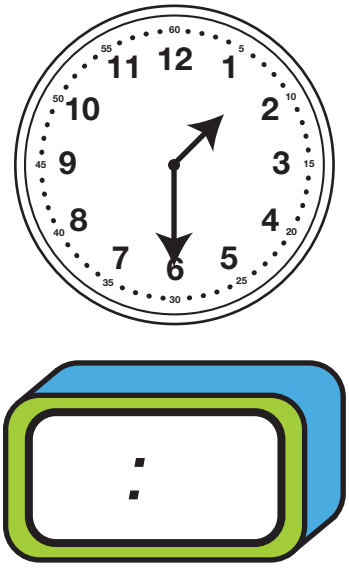

B.

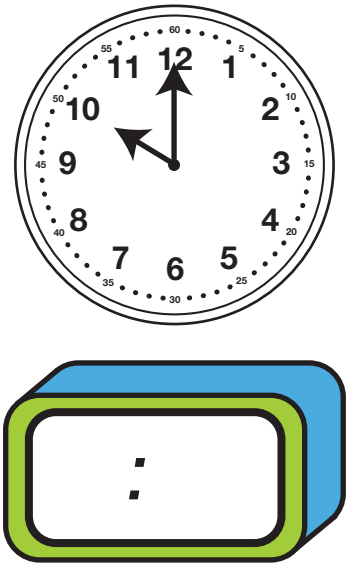

Copyright © Kendall Hunt Publishing Company