Copyright © Kendall Hunt Publishing Company

Name _____ Date _____

Seeing Ten

Use the ten frames to make ten to solve the problems. Follow the example.

	Problem	Ten Frames	Number of Groups of 10	Number of Ones Left Over	Sum
	Example 9 + 4	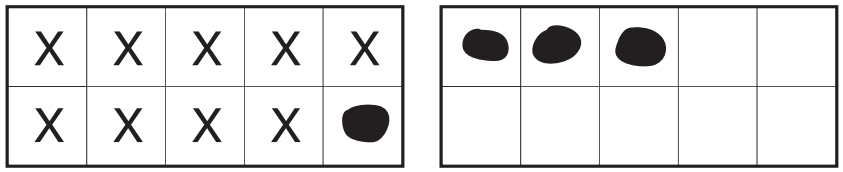 Number sentence 9 + 1 + 3 = 13	1	3	13
A.	7 + 5	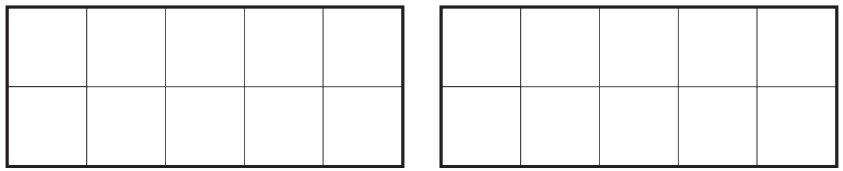 Number sentence _____			
B.	6 + 5	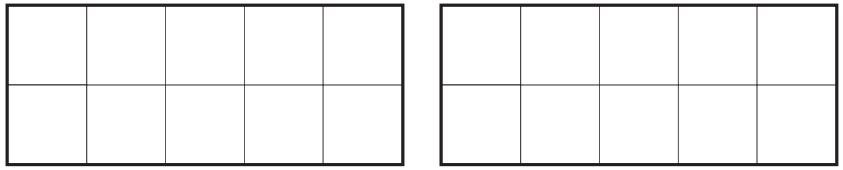 Number sentence _____			