Name _____ Date _____

Trip to Grandma's Corner Store

Solve the following problems. Show or tell how you solved them and write a number sentence for each problem. Use number lines, ten frames, connecting cubes, or a drawing to help you.

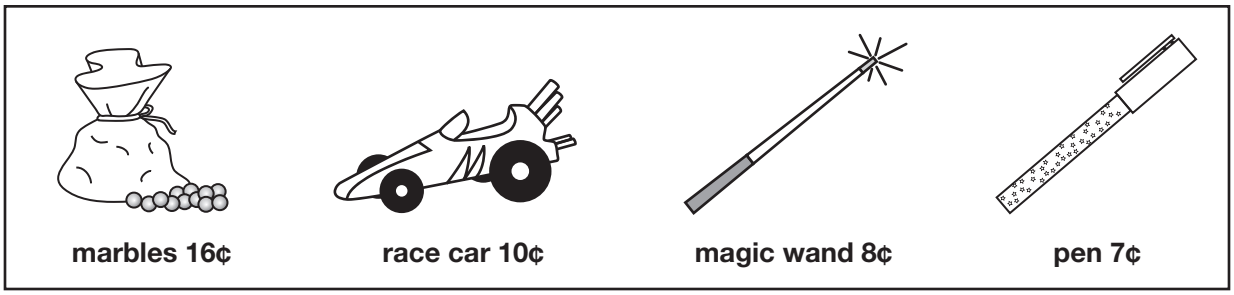

1.

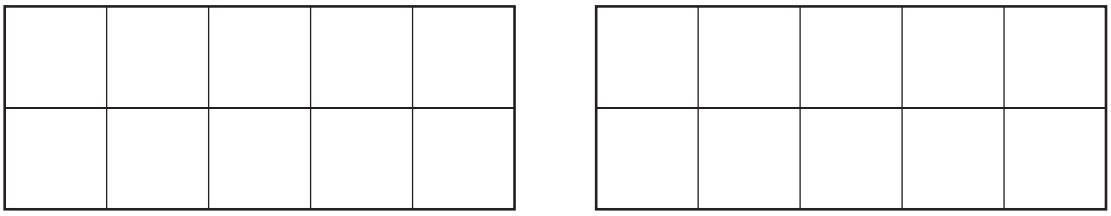

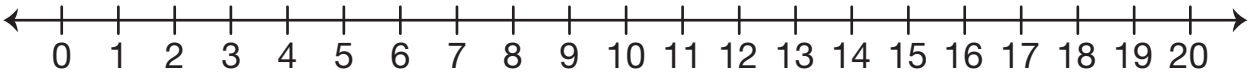

You have 15¢. You buy a magic wand. How much money do you have left?

Number sentence _____

Copyright © Kendall Hunt Publishing Company