Name _____ Date _____

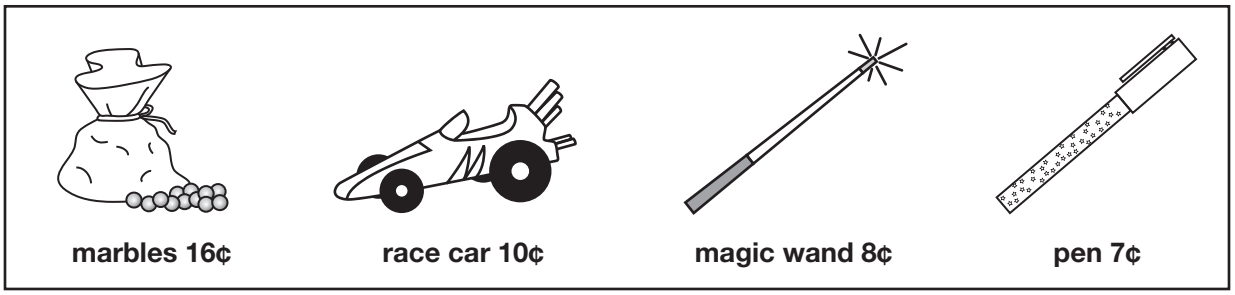

2.

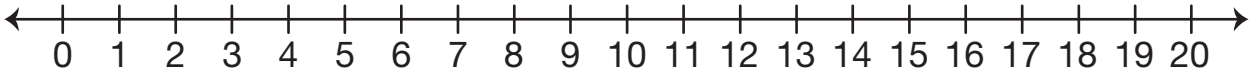

Mark has 9¢. How much more money does he need if he wants to buy the bag of marbles?

Number sentence _____

3.

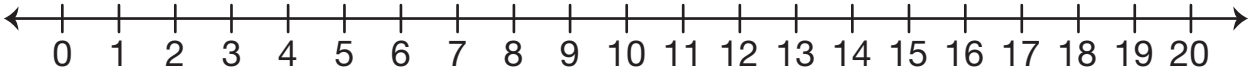

How much more is the race car than the pen?

Number sentence _____

Copyright © Kendall Hunt Publishing Company