Name _____ Date _____

3. One cage has 7 monkeys. Another cage has 8 more than the first cage. How many monkeys are in the second cage?

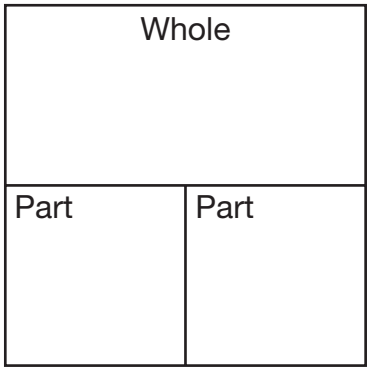

Show the problem in a diagram:

Use a ten frame:

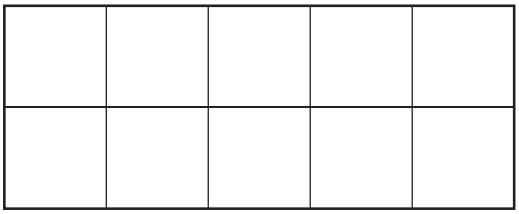

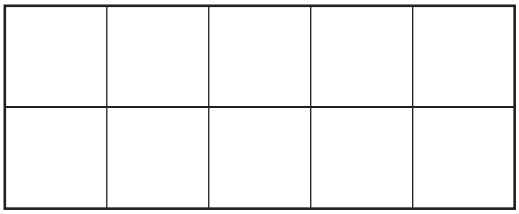

Use a number line:

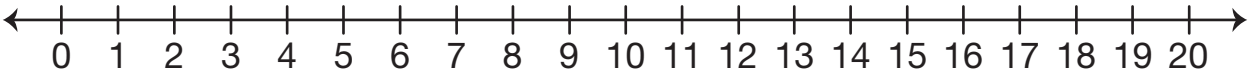

Number sentence _____

Copyright © Kendall Hunt Publishing Company