Name _____ Date _____

Pockets

Solve and write a number sentence.

A.

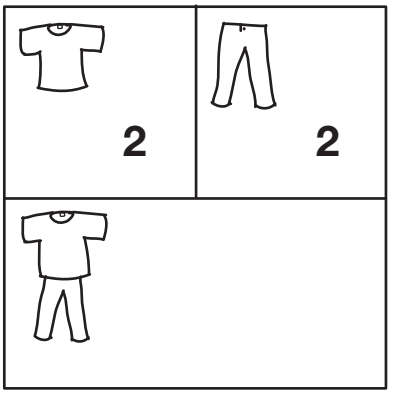

_____

B.

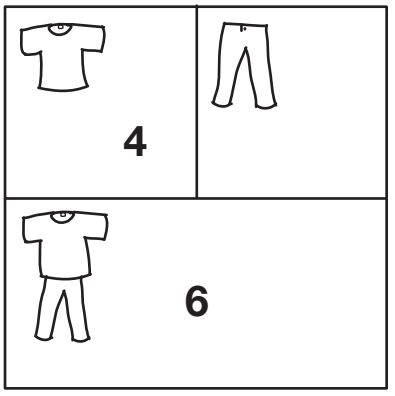

_____

C.

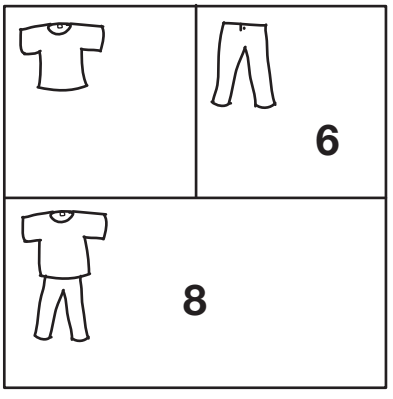

_____

D.

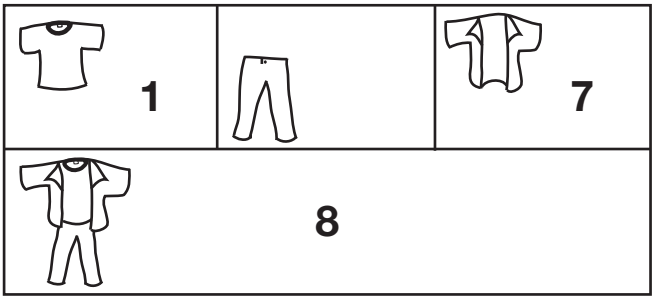

_____

E. Jack is wearing clothes with 6 pockets and Jill is wearing clothes with 2 pockets. How many more pockets is Jack wearing?

Number sentence _____

Copyright © Kendall Hunt Publishing Company