Name _____ Date _____

Make Ten with Irma

Homework

Dear Family Member:

Students are practicing the make-ten strategy to solve addition problems. Help your child name the tens partners as they use this strategy. For example, 8 + 2 = 10 and 6 + 4 = 10.

Thank you.

1.

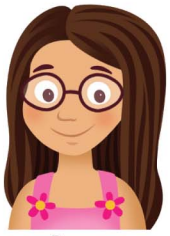

Help Irma solve 9 + 6.

Irma

I have 9. I need to add 6 more.

9 + 6

What number do I put with 9 to make 10?

9 + ☐ = 10

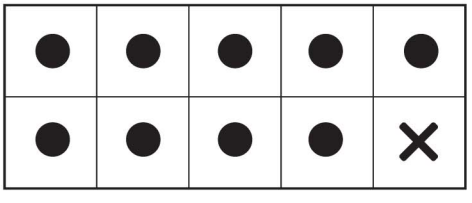

How can I split 6 to get the partner number for 9?

6

☐ ☐

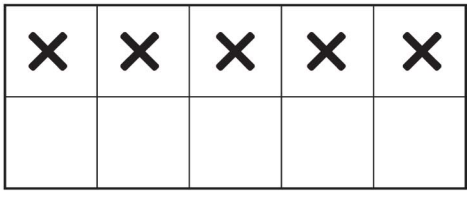

10 + 5 = ☐

So 9 + 6 = ☐

Copyright © Kendall Hunt Publishing Company

Name _____ Date _____

2. Show how to solve 7 + 5 using Irma's strategy.
Write a number sentence.

Number sentence _____

3. Show how to solve 4 + 8 using Irma's strategy.
Write a number sentence.

Number sentence _____

4. Show how to solve 6 + 7 using Irma's strategy.
Write a number sentence.

Number sentence _____

Copyright © Kendall Hunt Publishing Company