Name _____ Date _____

Use Other Facts

Look at each pair of facts. Show or tell how you can use one fact to solve another. Use cubes, number lines, or ten frames.

A. 5 + 5 | 5 + 6

B. 7 + 3 | 7 + 4

C. 4 + 6 | 3 + 6

Copyright © Kendall Hunt Publishing Company